Measuring Weight | KG and G

Observe the scales and write the weight of each object.

1)

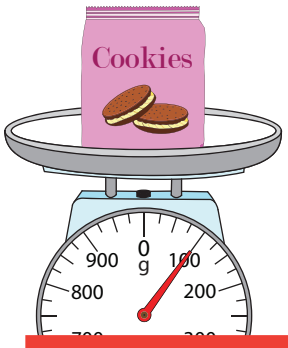

2)

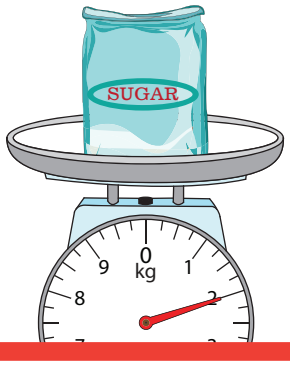

3)

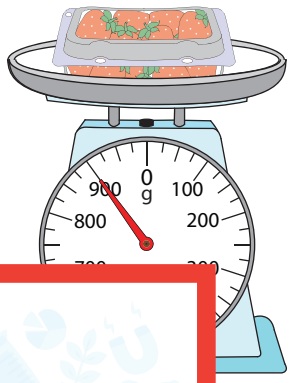

_g

4)

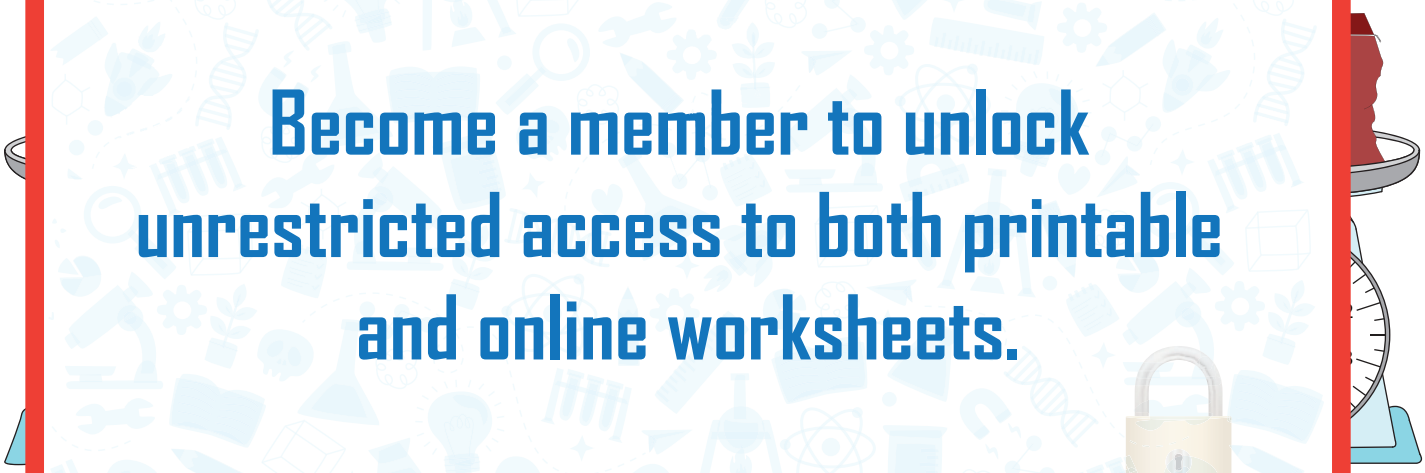

_kg

Preview

Become a member to unlock unrestricted access to both printable and online worksheets.

www.tutoringhour.com

7)

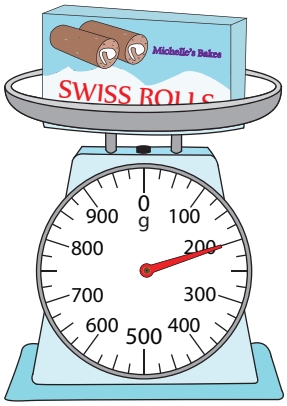

_____ g

8)

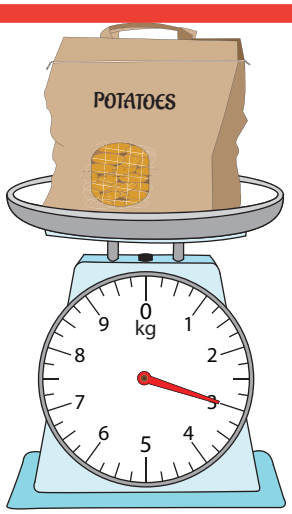

_____ kg

9)

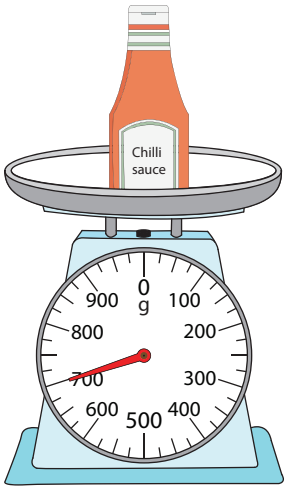

_____ g