Measuring Weight | Pounds & Ounces

Observe the scales and write the weight of each object.

1)

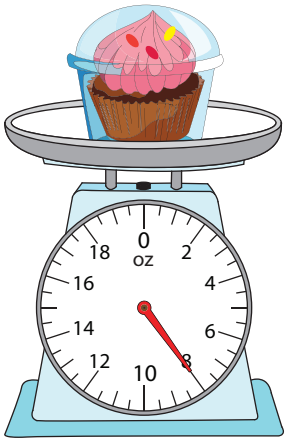

_____ oz

2)

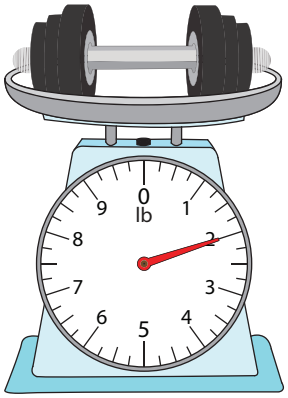

_____ lb

3)

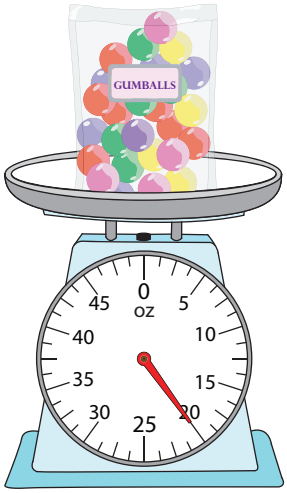

_____ oz

4)

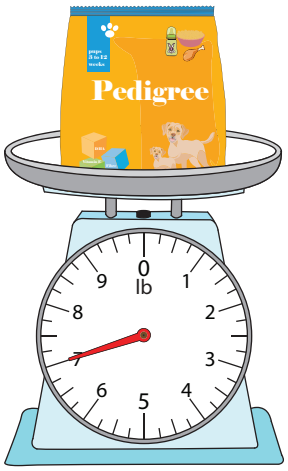

_____ lb

5)

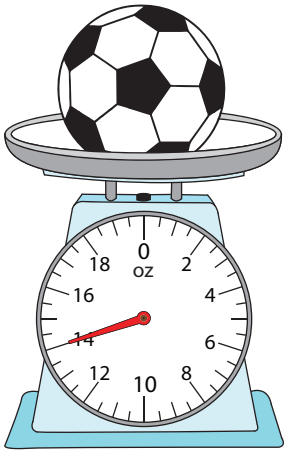

_____ oz

6)

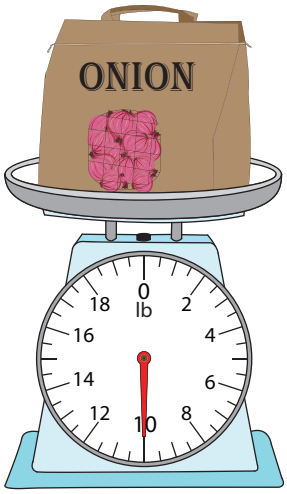

_____ lb

7)

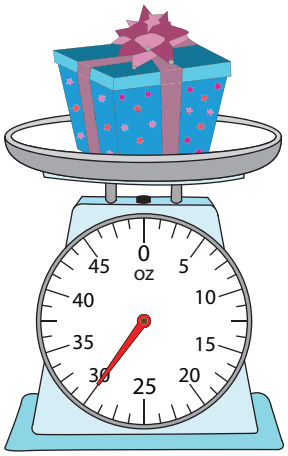

_____ oz

8)

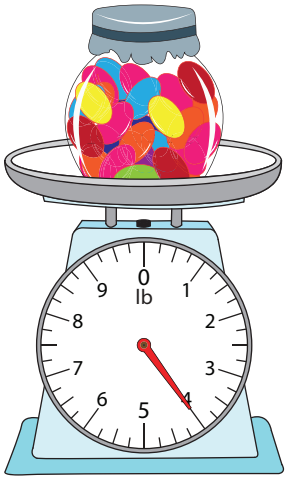

_____ lb

9)

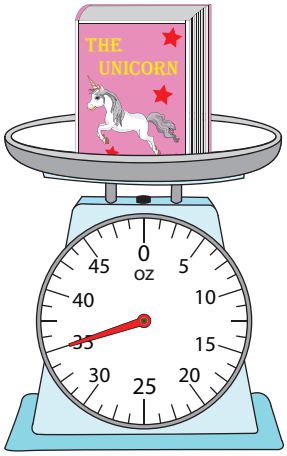

_____ oz