Measuring Weight | Pounds & Ounces

Answer Key

Measure the weight of each object.

1)

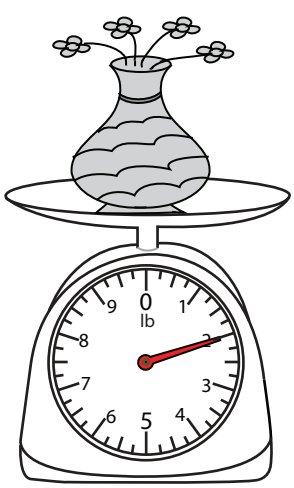

2 lb

2)

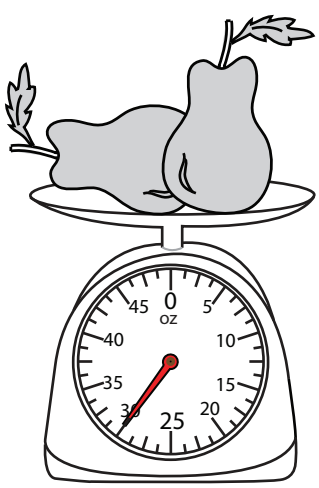

30 oz

3)

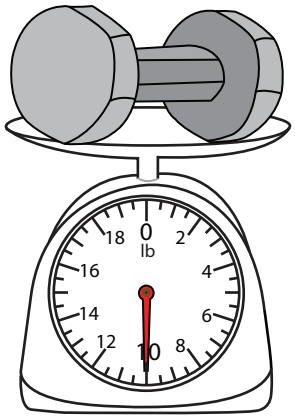

10 lb

4)

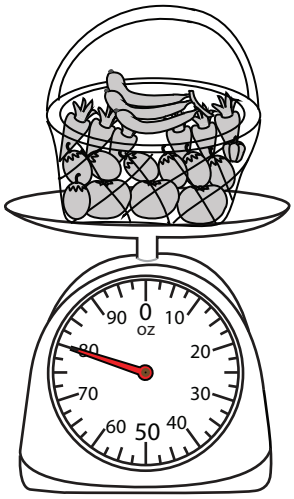

80 oz

5)

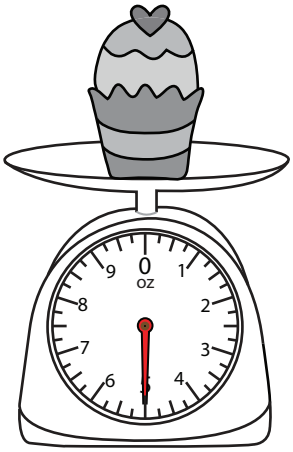

5 oz

6)

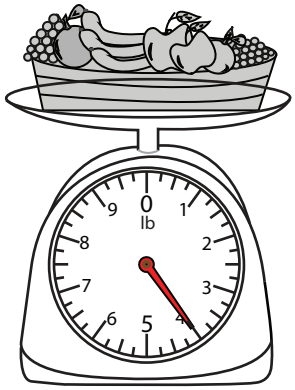

4 lb

7)

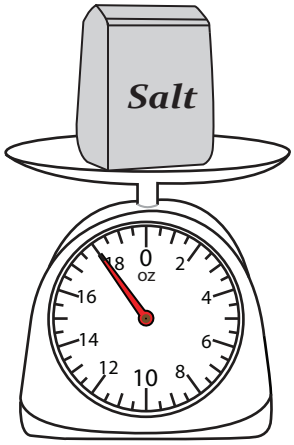

18 oz

8)

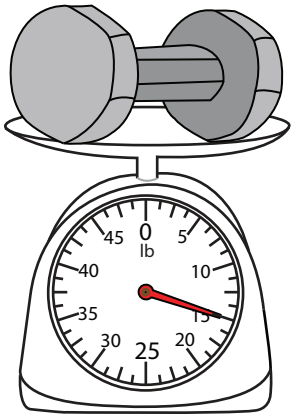

15 lb

9)

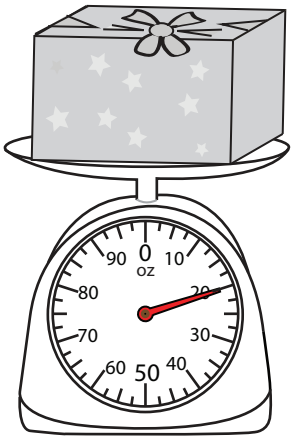

20 oz