# Measuring Weight | Pounds & Ounces

Measure the weight of each object.

1)

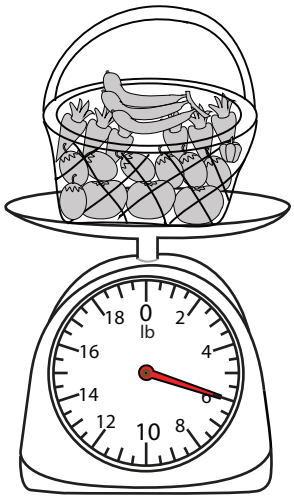


_____ lb

2)

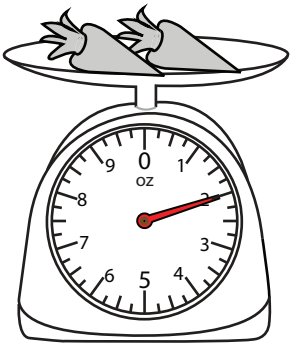


_____ oz

3)

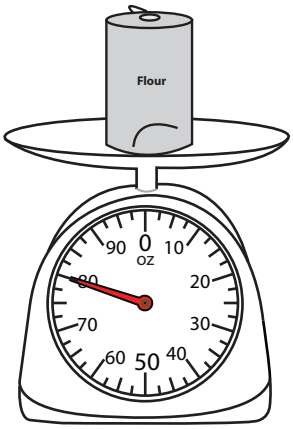


_____ oz

4)

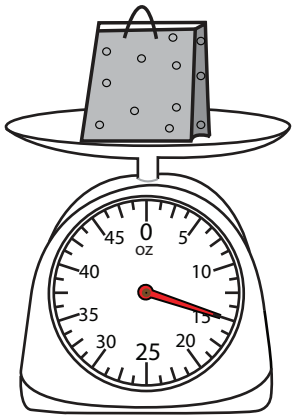


_____ oz

5)

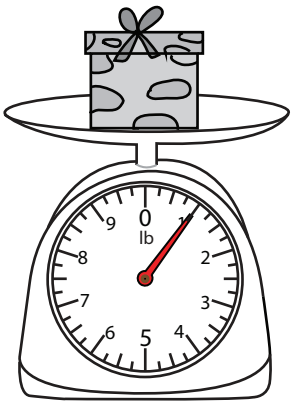


_____ lb

6)

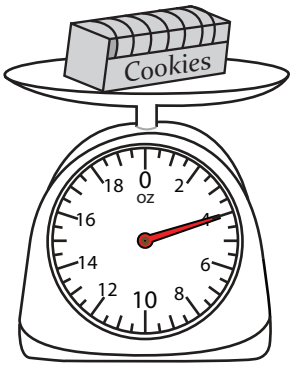


_____ oz

7)

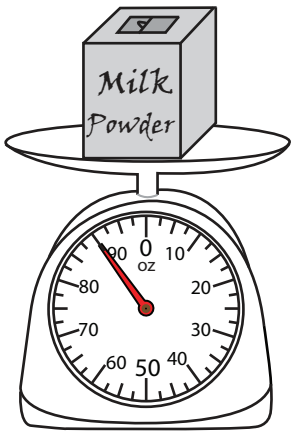


_____ oz

8)

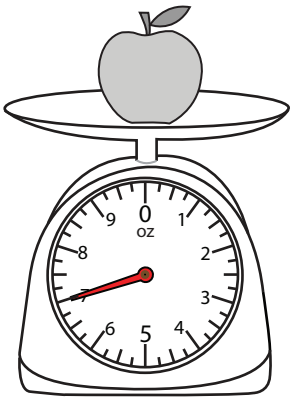


_____ oz

9)

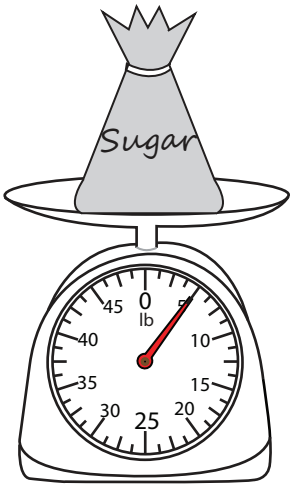


_____ lb