Measuring Weight | Pounds & Ounces

Answer Key

Measure the weight of each object.

1)

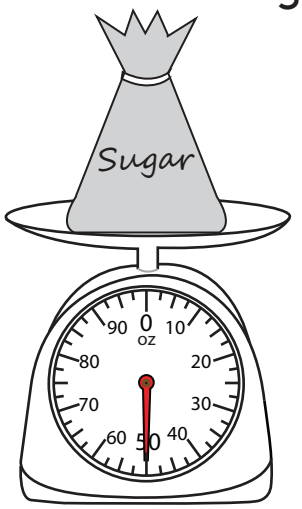

50 oz

2)

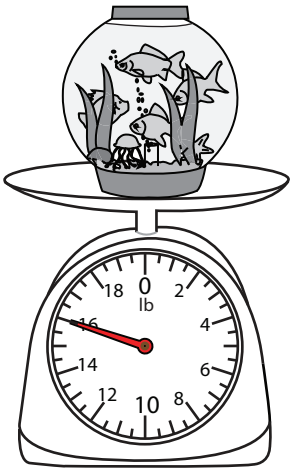

16 lb

3)

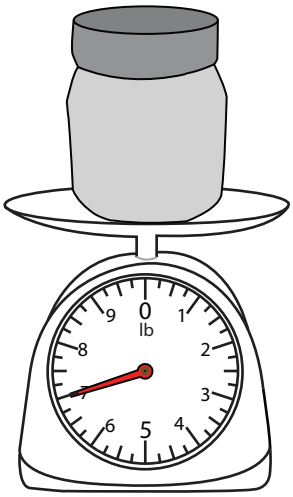

7 lb

4)

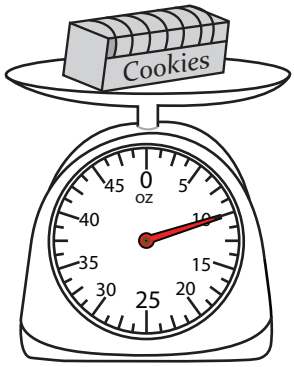

10 oz

5)

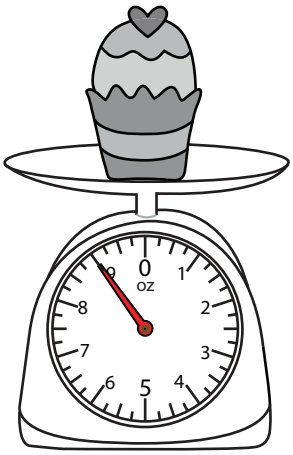

9 oz

6)

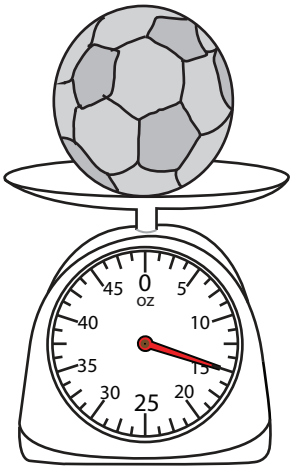

15 oz

7)

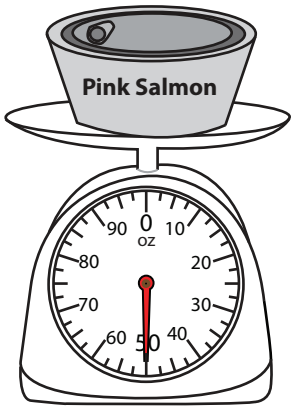

50 oz

8)

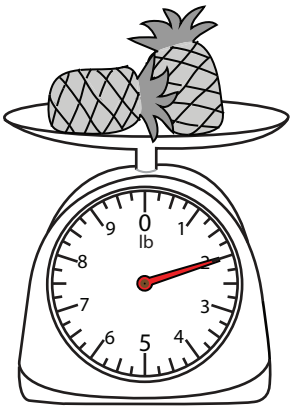

2 lb

9)

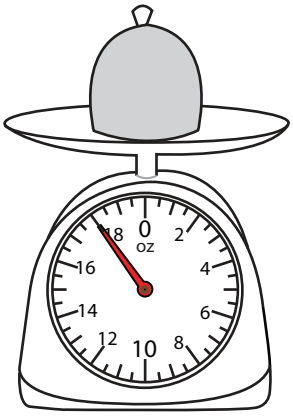

18 oz