Analog and Digital clocks

Match each analog clock to the digital clock that shows the same time.

1) 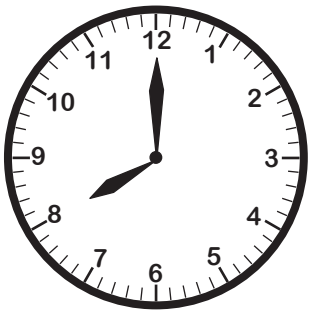

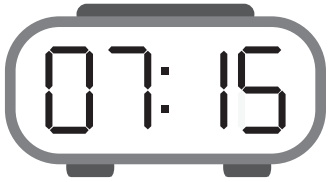

2)

3)

Preview

Become a member to unlock unrestricted access to both printable and online worksheets.

www.tutoringhour.com

4) 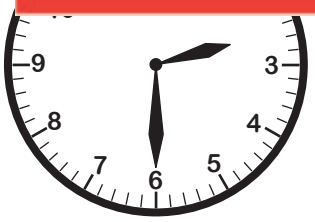

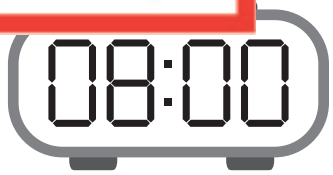

5) 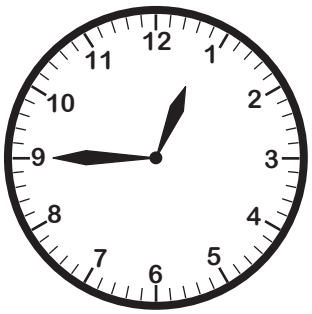

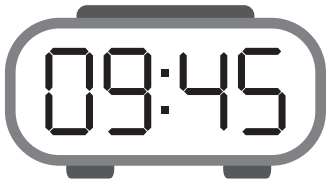