Telling Time

A) Read each clock and write the time.

1) 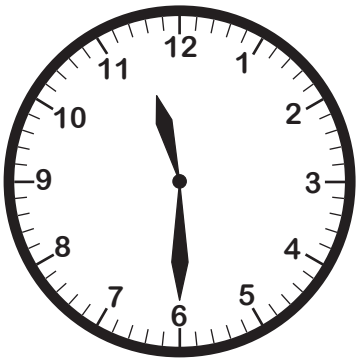

_____

2) 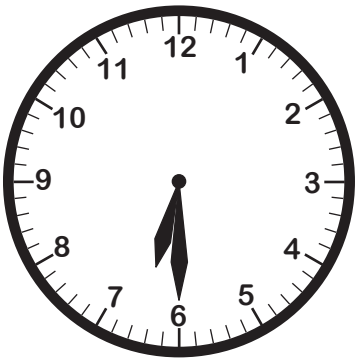

_____

3) 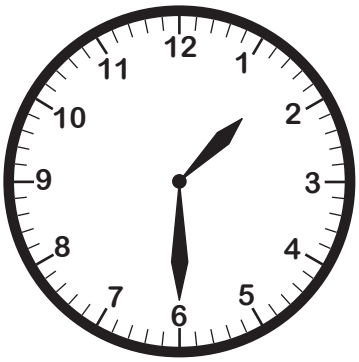

_____

4) 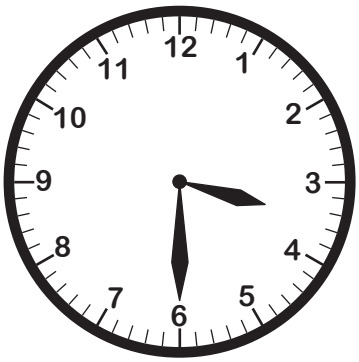

_____

5) 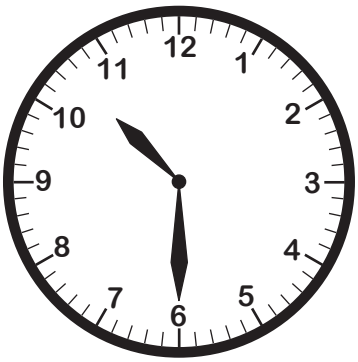

_____

6) 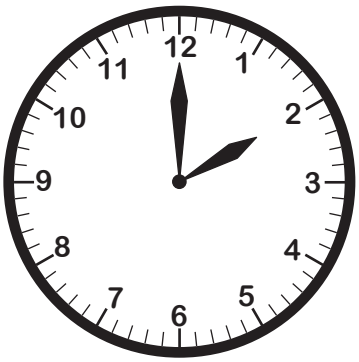

_____

B) 1) Choose the clock that shows 4:30.

a) 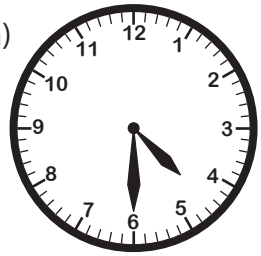

b) 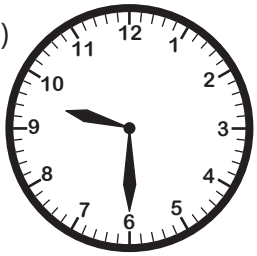

c) 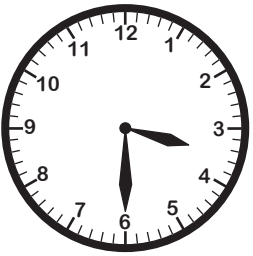

d) 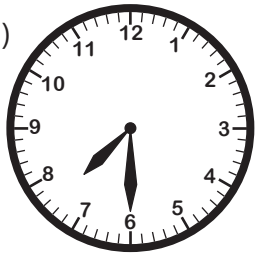

2) Choose the clock that shows 12:30.

a) 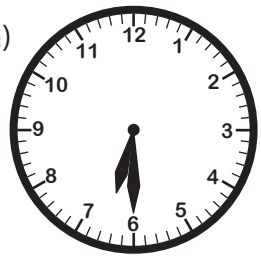

b) 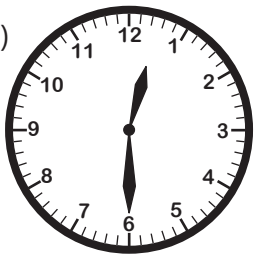

c) 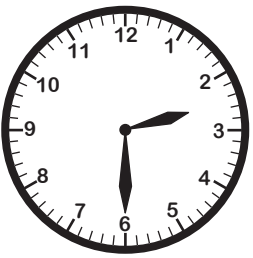

d) 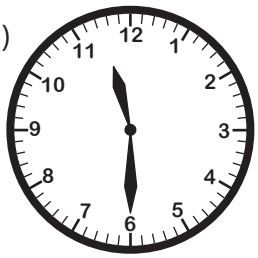