Telling Time

Answer Key

A) Read each clock and write the time.

1) 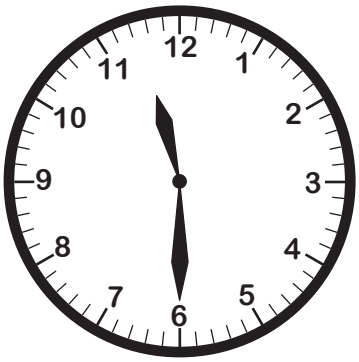

11:30

2) 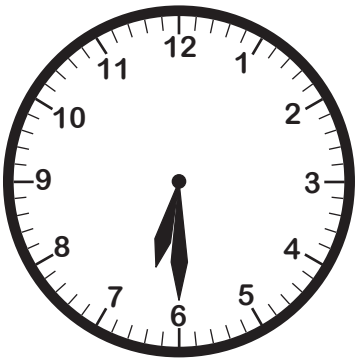

6:30

3) 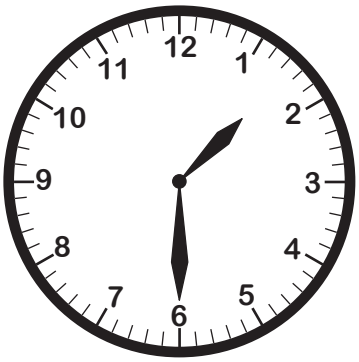

1:30

4) 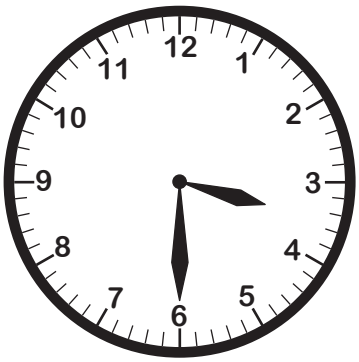

3:30

5) 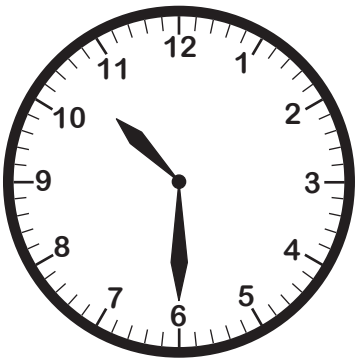

10:30

6) 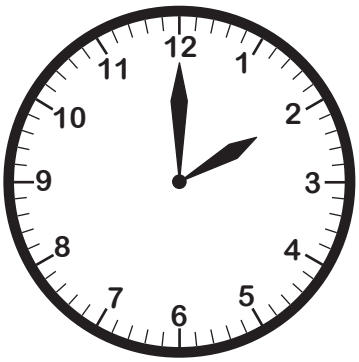

2:00

B) 1) Choose the clock that shows 4:30.

a) 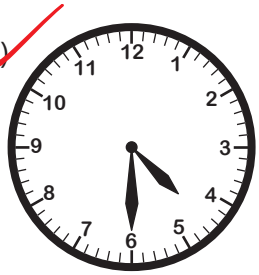

b) 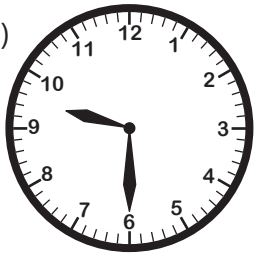

c) 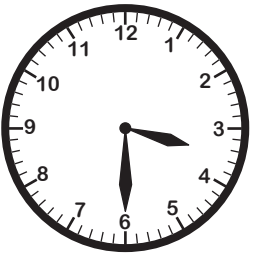

d) 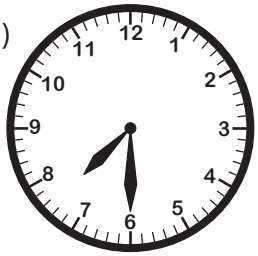

2) Choose the clock that shows 12:30.

a) 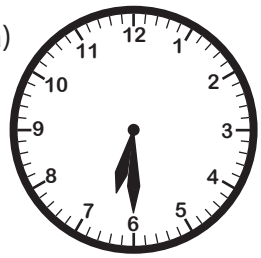

b) 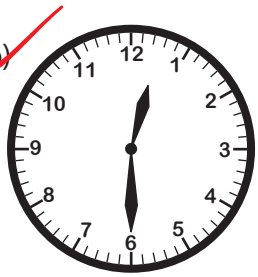

c) 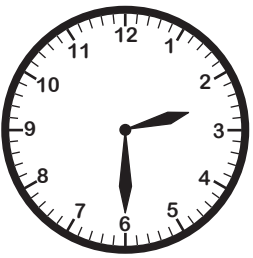

d) 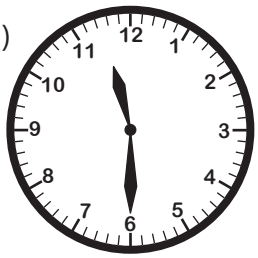