Telling Time

A) Read each clock and write the time.

1) 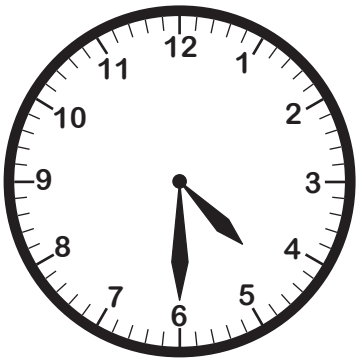

2) 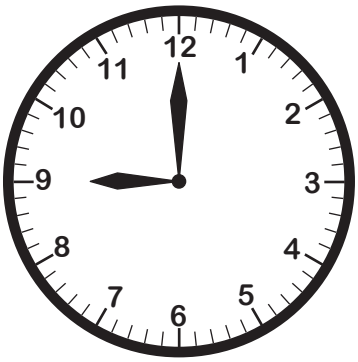

3) 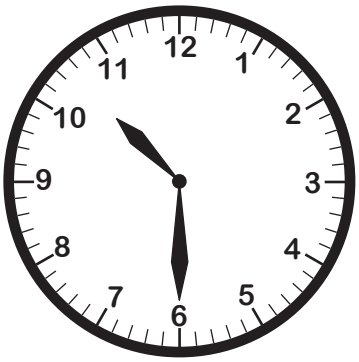

4) 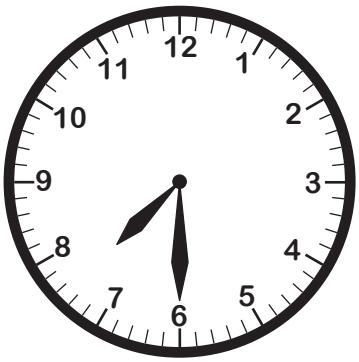

5) 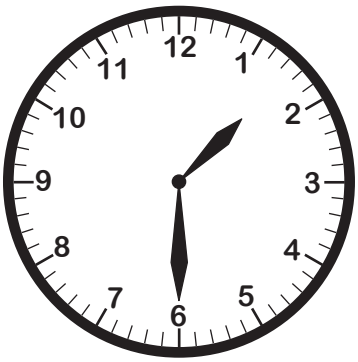

6) 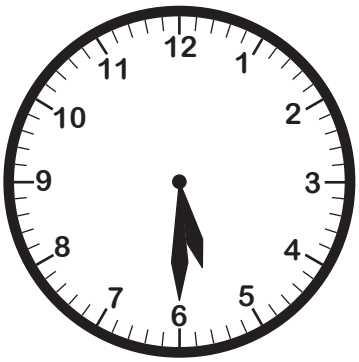

B) 1) Choose the clock that shows 2:30.

a) 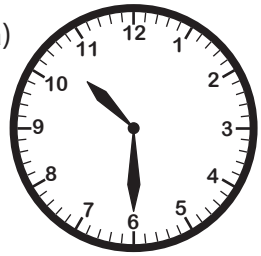

b) 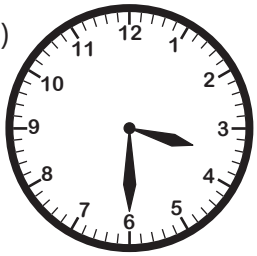

c) 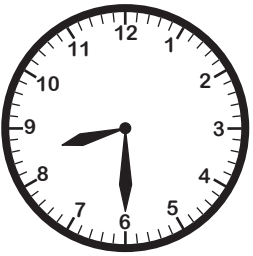

d) 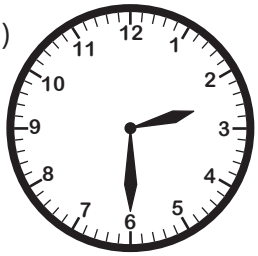

2) Choose the clock that shows 8:30.

a) 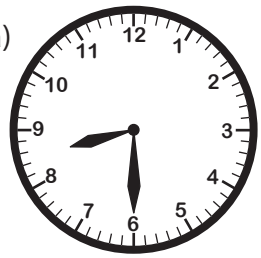

b) 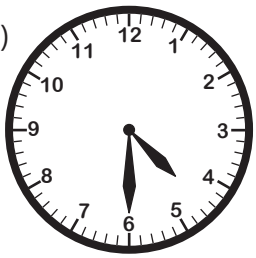

c) 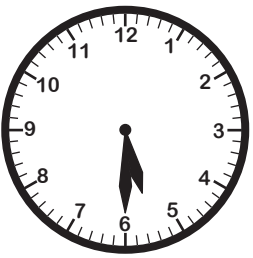

d) 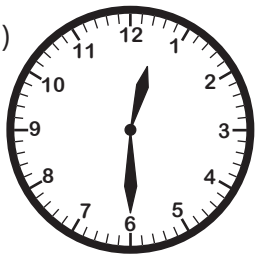