Telling Time

Answer Key

A) Read each clock and write the time.

1) 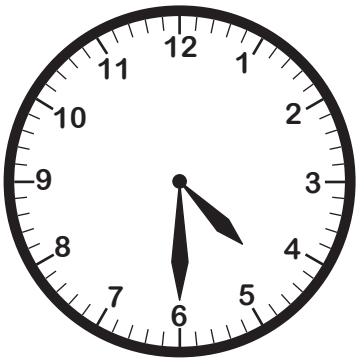

4:30

2) 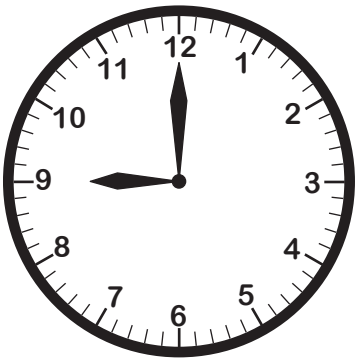

9:00

3) 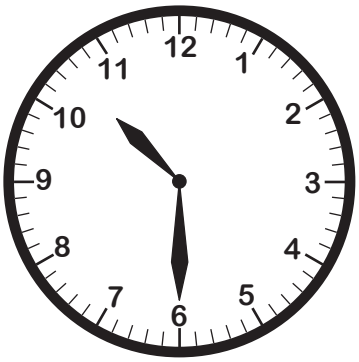

10:30

4) 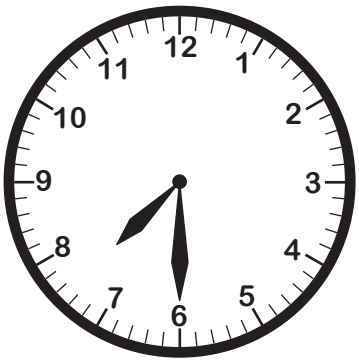

7:30

5) 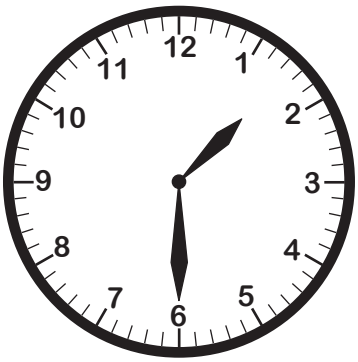

1:30

6) 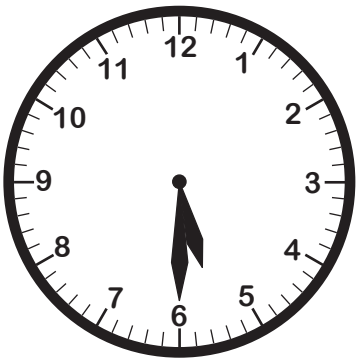

5:30

B) 1) Choose the clock that shows 2:30.

a) 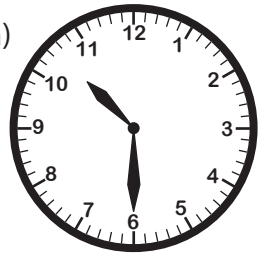

b) 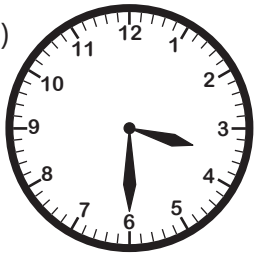

c) 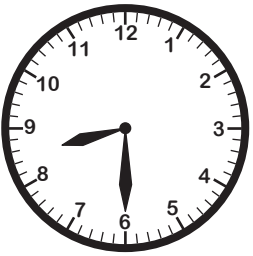

d) 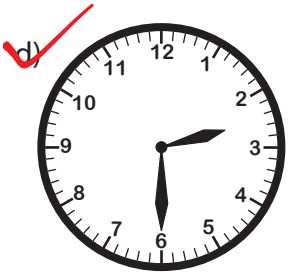

2) Choose the clock that shows 8:30.

a) 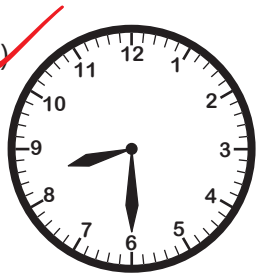

b) 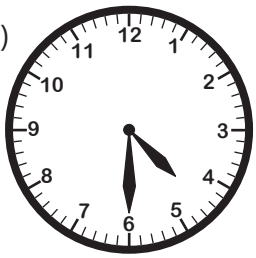

c) 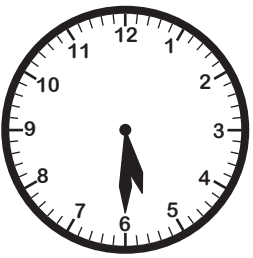

d) 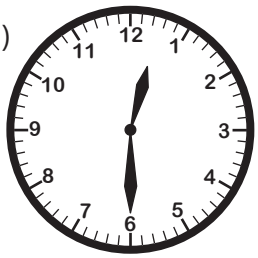