Telling Time

Answer Key

A) Read each clock and write the time.

1) 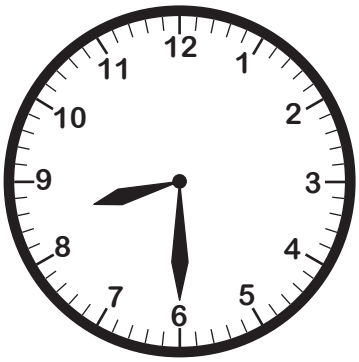

8:30

2) 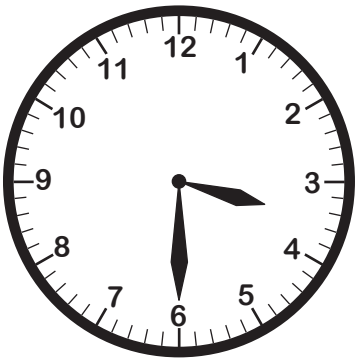

3:30

3) 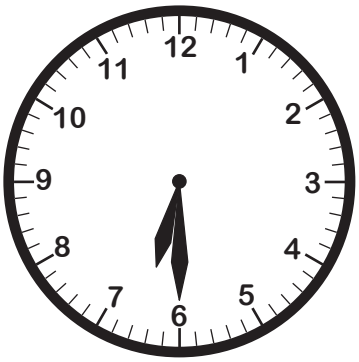

6:30

4) 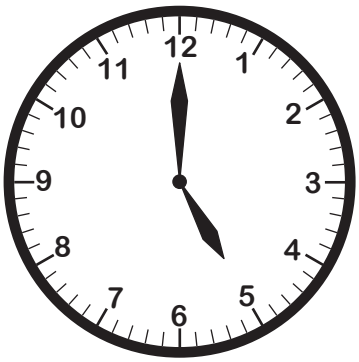

5:00

5) 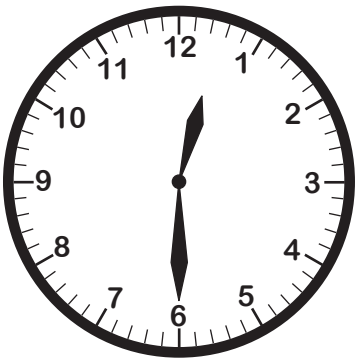

12:30

6) 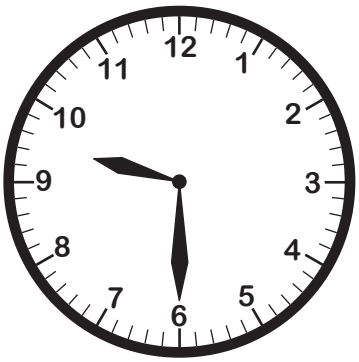

9:30

B) 1) Choose the clock that shows 7:30.

a) 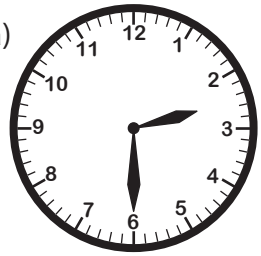

b) 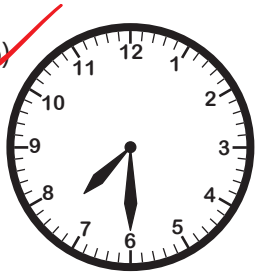

c) 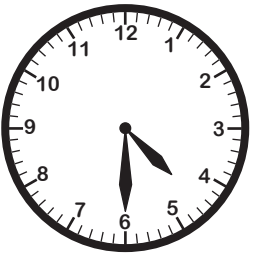

d) 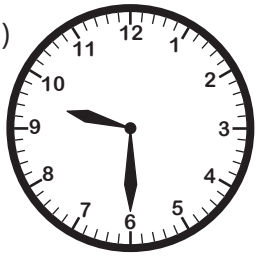

2) Choose the clock that shows 11:30.

a) 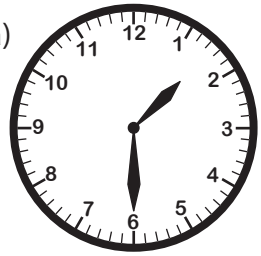

b) 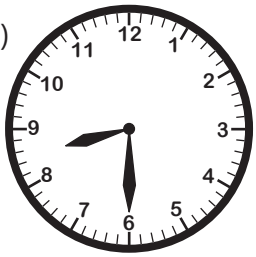

c) 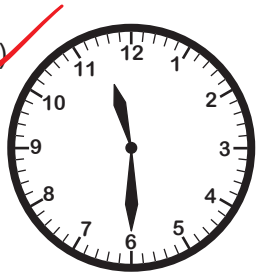

d) 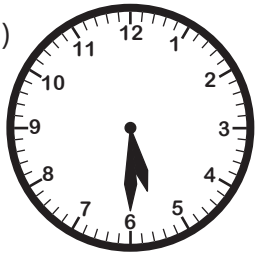