Converting Temperatures | Celsius to Fahrenheit

Color to depict the given °C temperature on each thermometer, and write its equivalent in °F.

1)

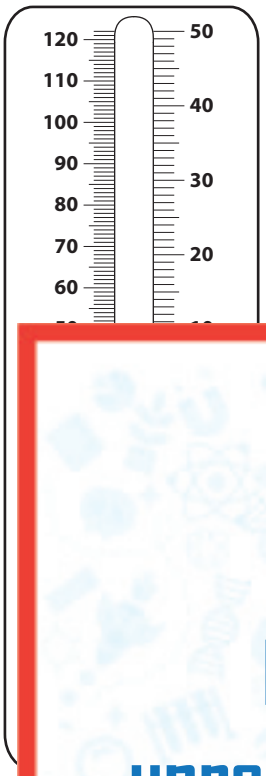

2)

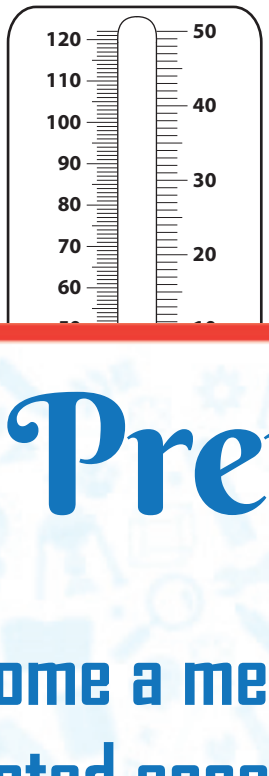

3)

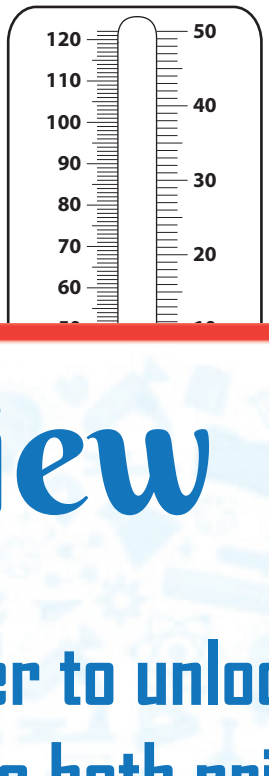

4)

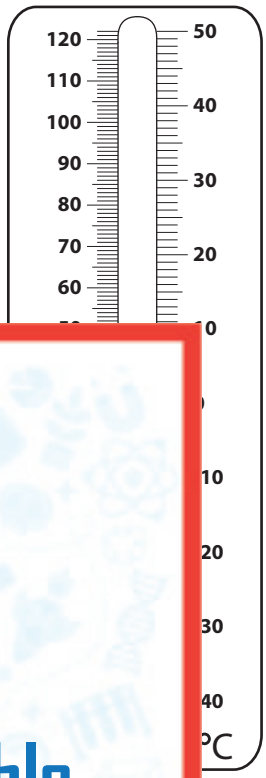

1 _____ °F

5)

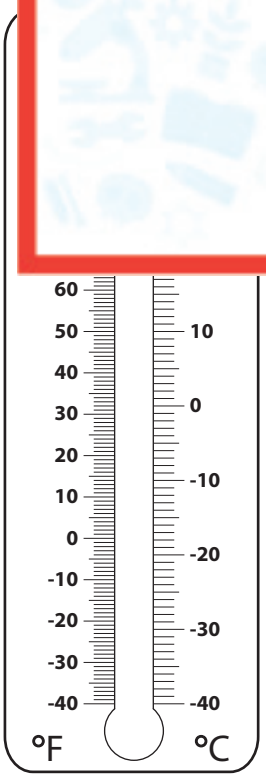

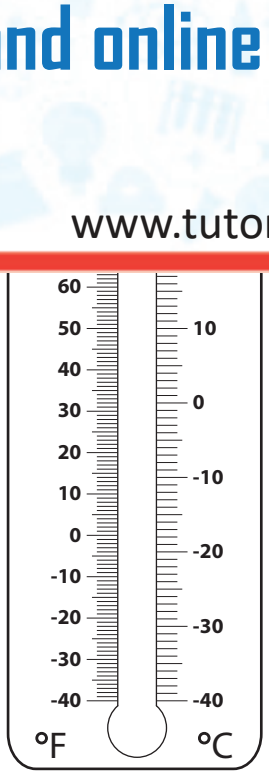

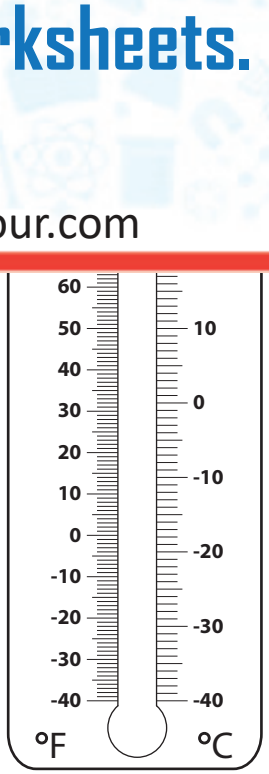

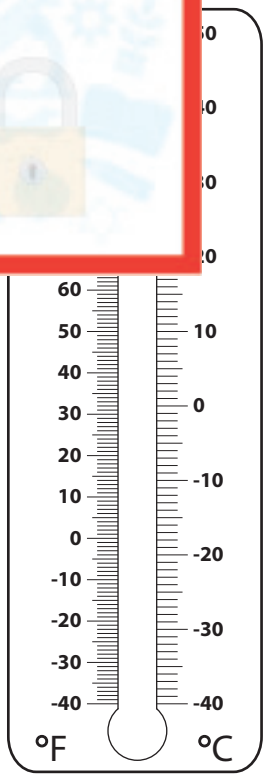

–5°C = _____ °F 10°C = _____ °F 40°C = _____ °F –35°C = _____ °F

Preview

Become a member to unlock unrestricted access to both printable and online worksheets.

www.tutoringhour.com