# Converting Temperatures | Celsius to Fahrenheit

Color to depict the given °C temperature on each thermometer, and write its equivalent in °F.

1) 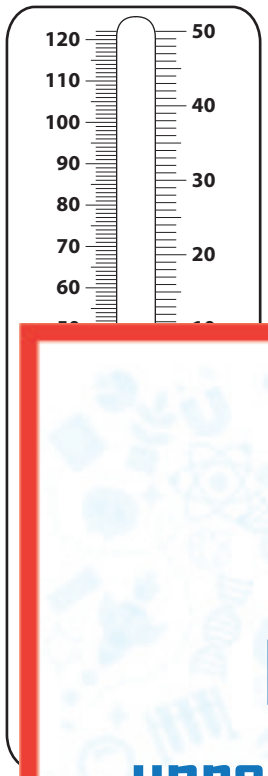


2) 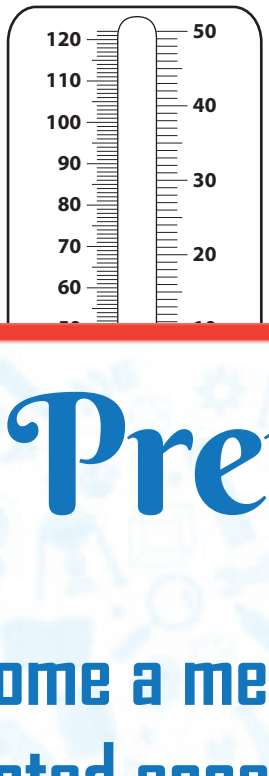


3) 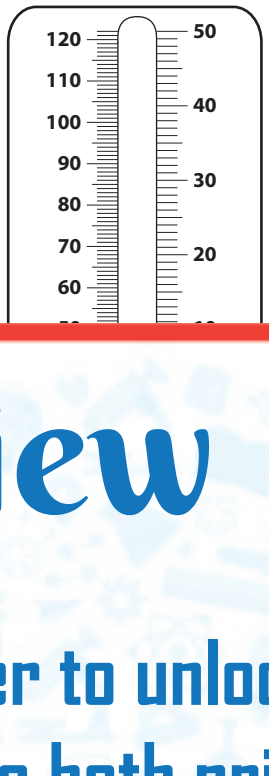


4) 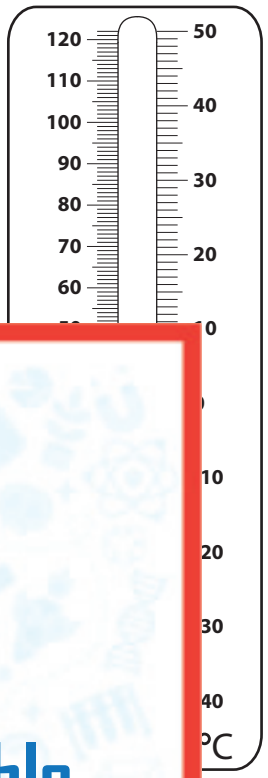


4 ____ °F

5) 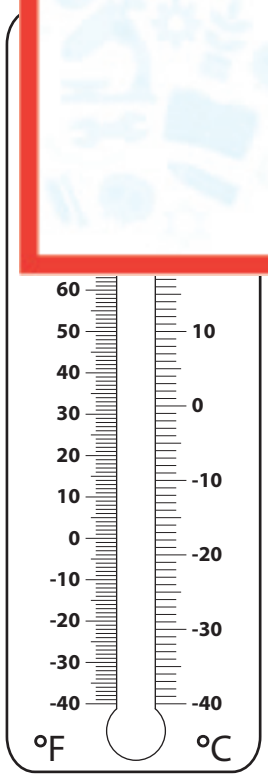


15°C = _____ °F

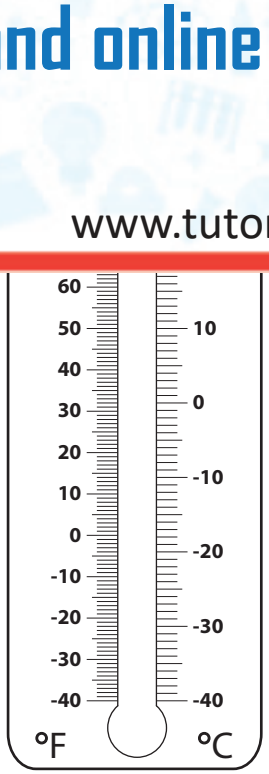


0°C = _____ °F

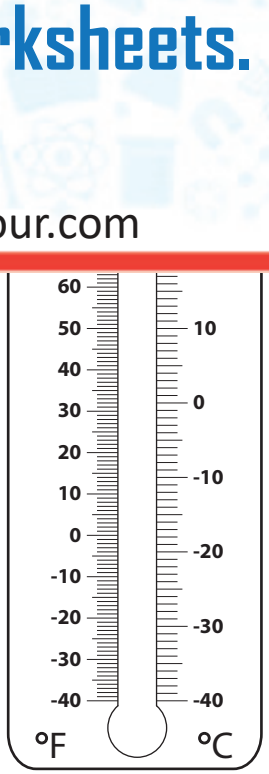


–35°C = _____ °F

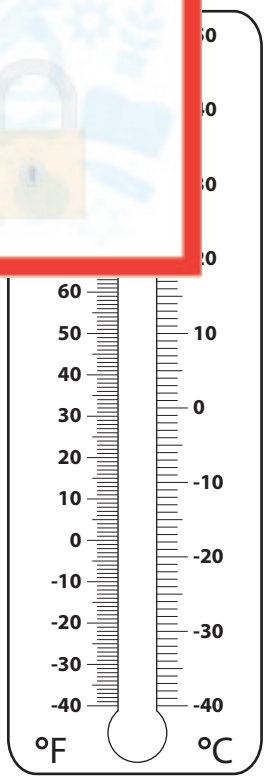


–25°C = _____ °F

Preview

Become a member to unlock unrestricted access to both printable and online worksheets.

www.tutoringhour.com