Representing Objects Using Tally Marks

Count the objects in each set by drawing tally marks.

Count	Tally Marks	Number
1) 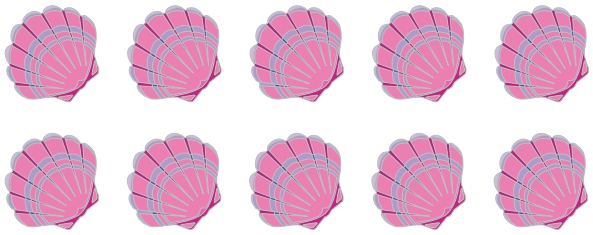		
2) 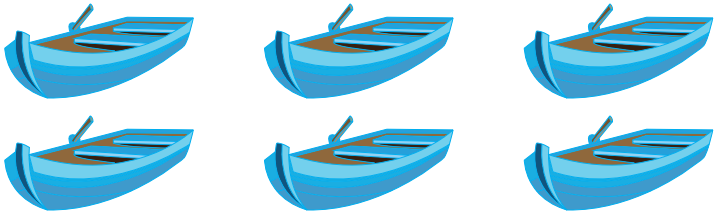		
3) 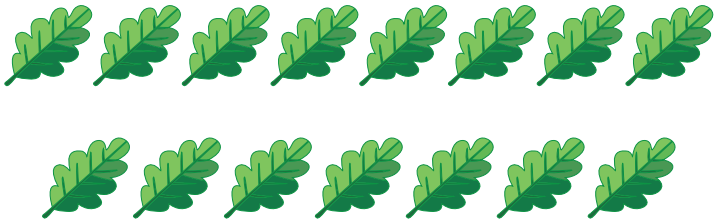		
4) 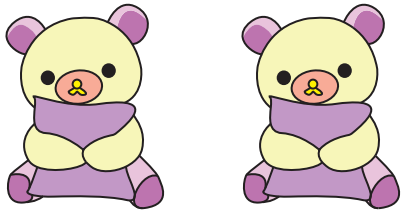		
5) 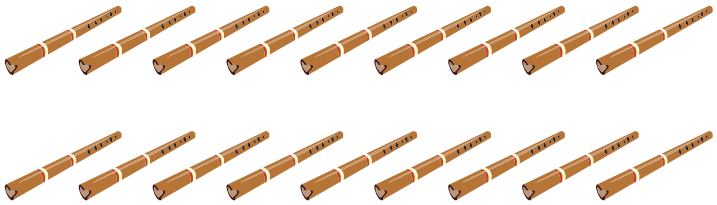		
6) 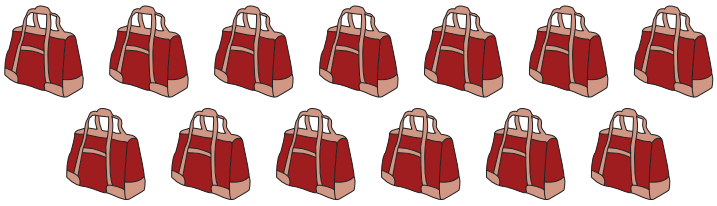		