Representing Objects Using Tally Marks

Answer Key

Count the objects in each set by drawing tally marks.

Count	Tally Marks	Number
1) 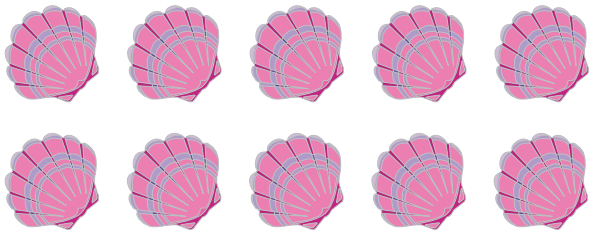	𝍸 𝍸	10
2) 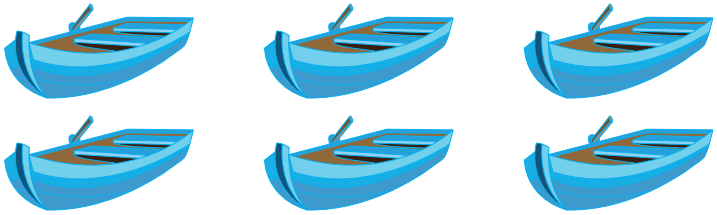	𝍸 |	6
3) 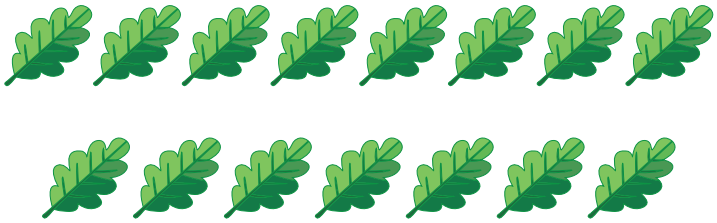	𝍸 𝍸 𝍸	15
4) 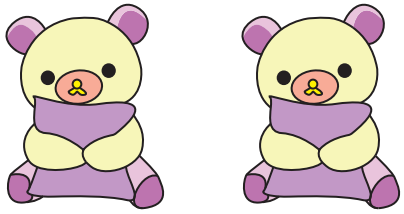	||	2
5) 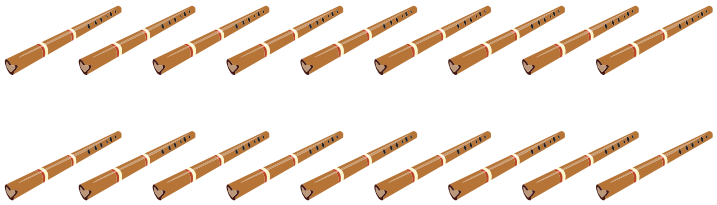	𝍸 𝍸 𝍸 |||	18
6) 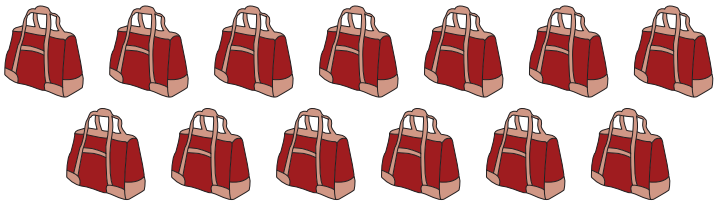	𝍸 𝍸 |||	13