Representing Objects Using Tally Marks

Answer Key

Count the objects in each set by drawing tally marks.

Count	Tally Marks	Number
1) 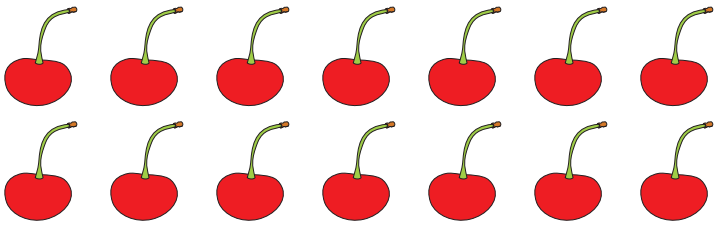	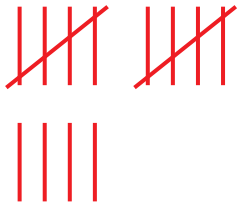	14
2) 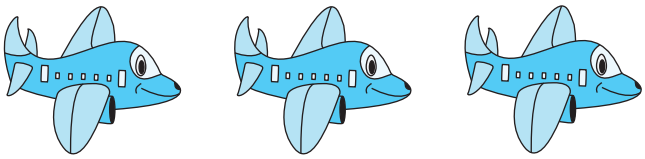	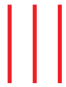	3
3) 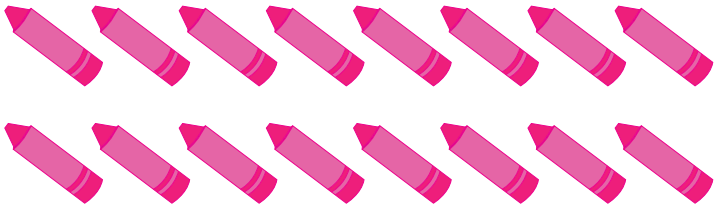	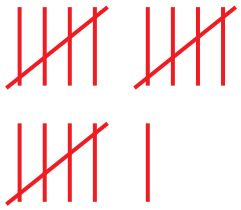	16
4) 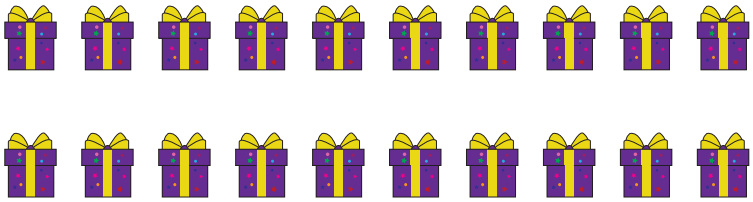	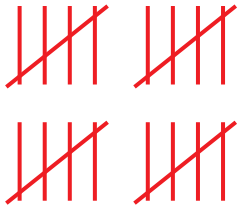	20
5) 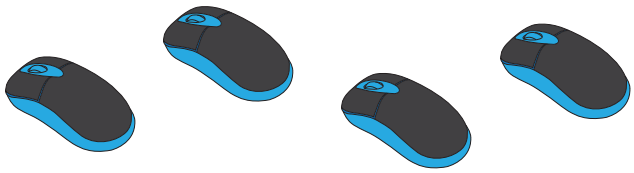	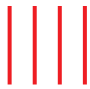	4
6) 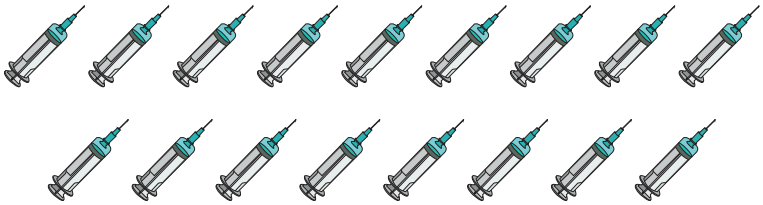	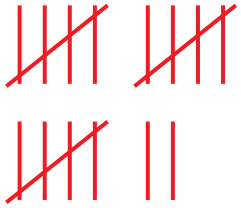	17