Representing Objects Using Tally Marks

Answer Key

Count the objects in each set by drawing tally marks.

Count	Tally Marks	Number
1) 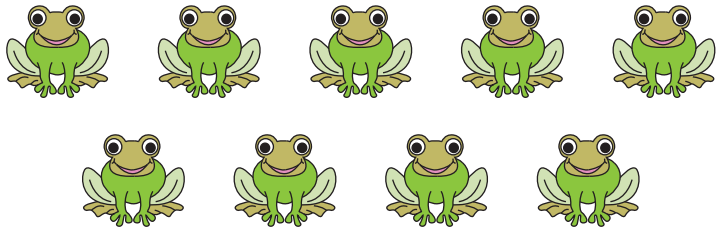	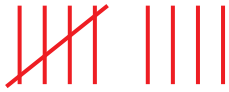	9
2) 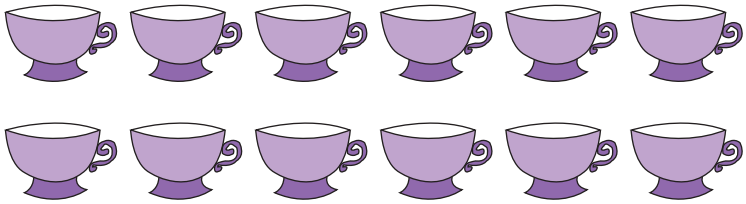	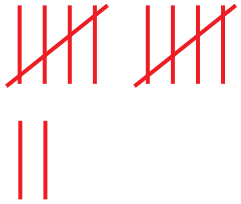	12
3) 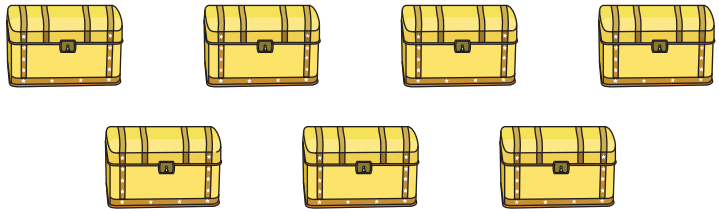	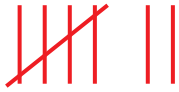	7
4) 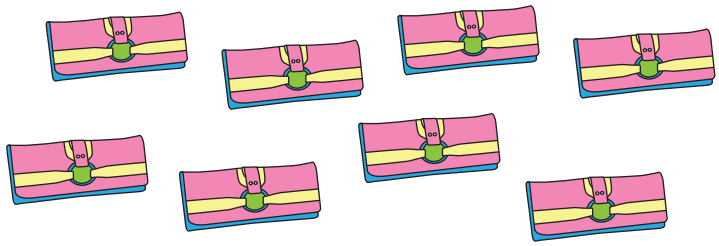	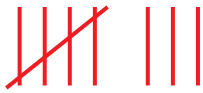	8
5) 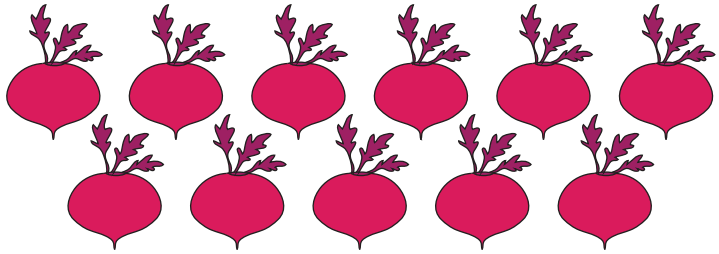	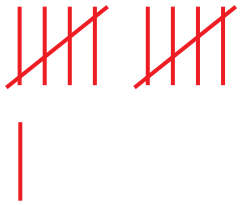	11
6) 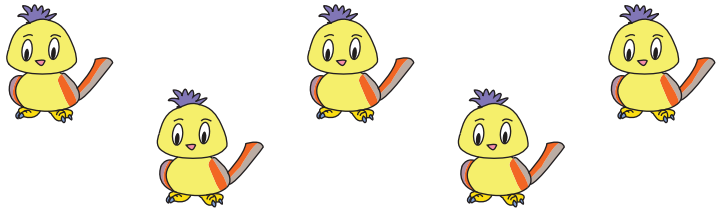	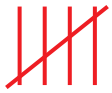	5