Tall vs. Short

1)

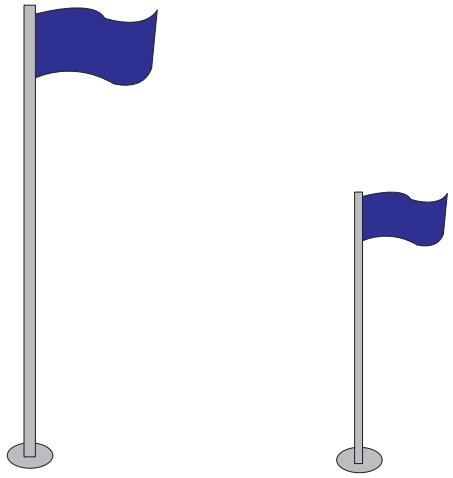

Which is taller?

2)

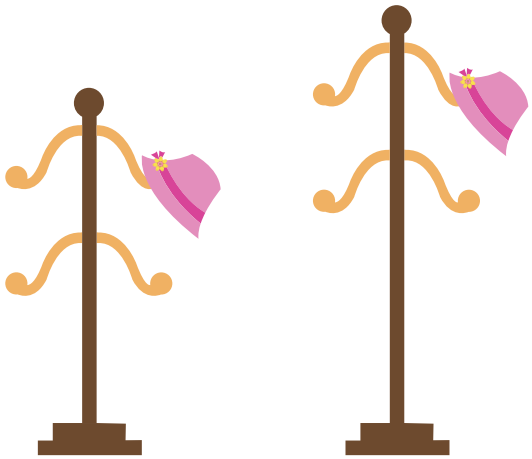

Which is shorter?

3)

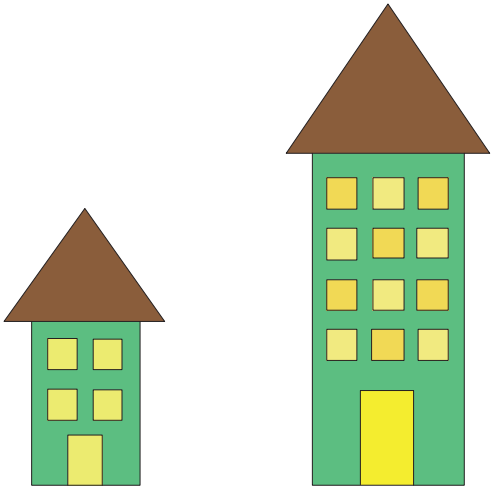

Which is shorter?

4)

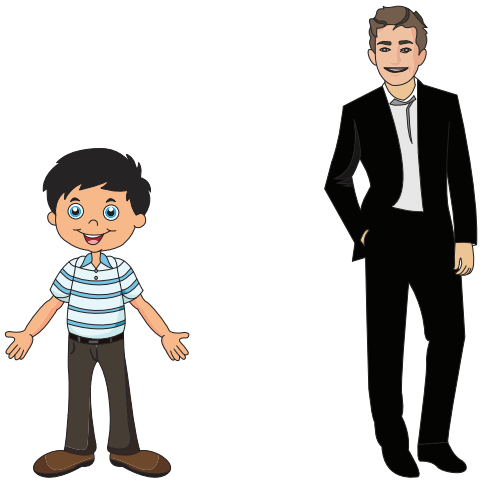

Who is taller?

5)

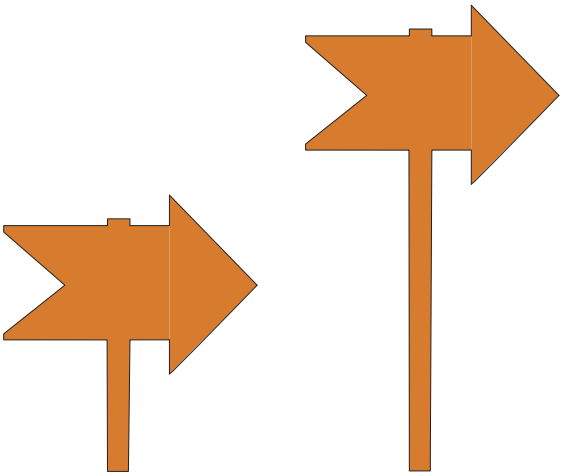

Which is taller?

6)

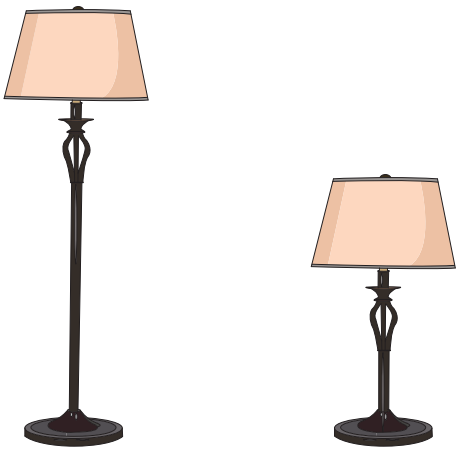

Which is shorter?