Tall vs. Short

1)

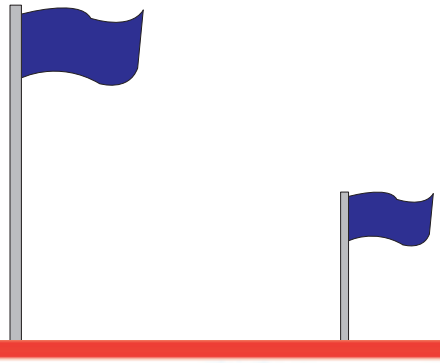

Which is taller?

2)

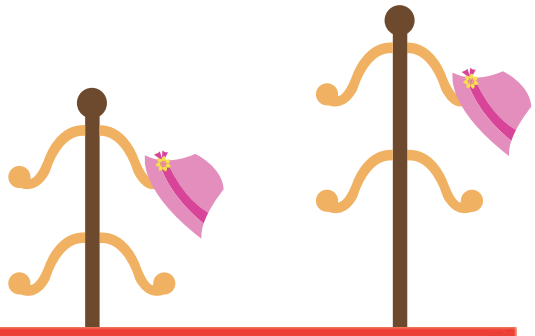

Which is shorter?

3) W

Preview

Become a member to unlock unrestricted access to both printable and online worksheets.

www.tutoringhour.com

5)

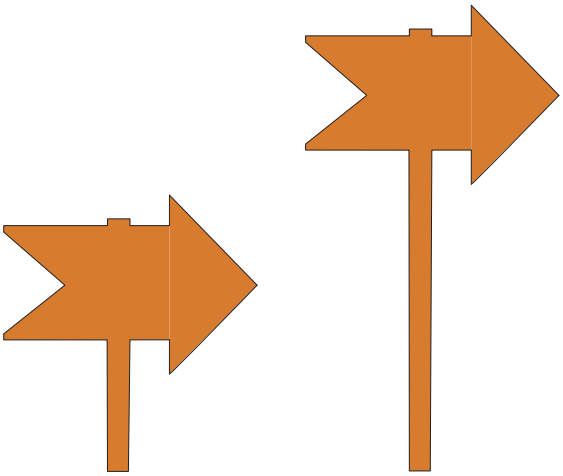

Which is taller?

6)

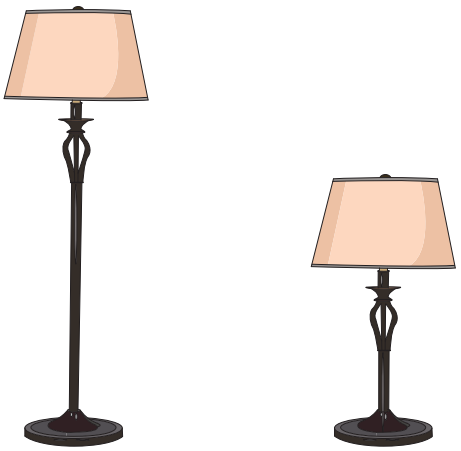

Which is shorter?