



# Tall vs. Short

Answer Key


1) Which is taller?




2) Which is shorter?



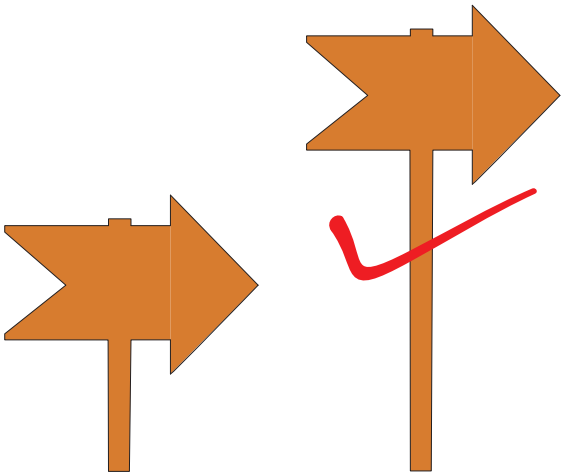
3) Which is shorter?



4) Who is taller?



5) Which is taller?



6) Which is shorter?

