# Subtraction within 20

Count the pictures and write the subtraction sentence to represent each model.

1)

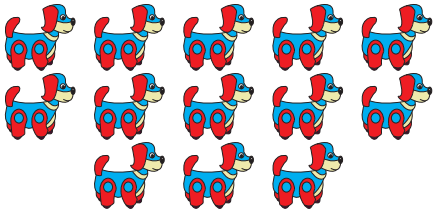

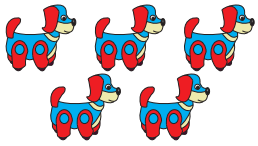

_ _ _ =

2)

3)

4)

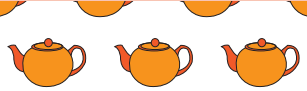

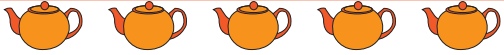

_ _ _ =

5)

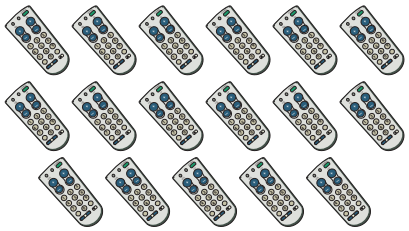

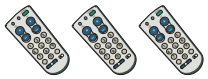

_ _ _ =

Preview

Become a member to unlock unrestricted access to both printable and online worksheets.

www.tutoringhour.com