Subtraction within 10

Count the pictures in each set and write the difference.

1) 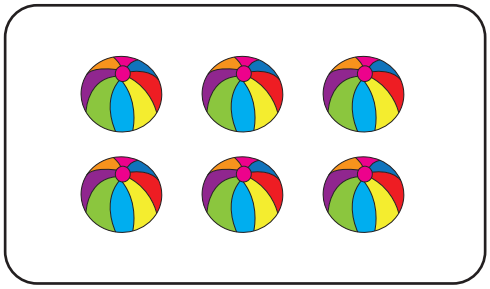 – 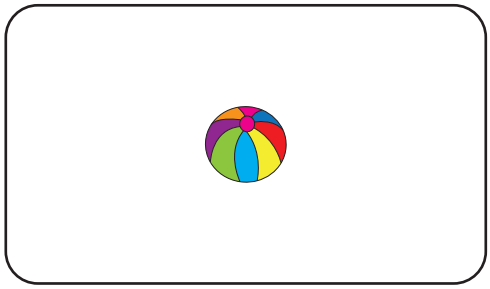 = _____

2) 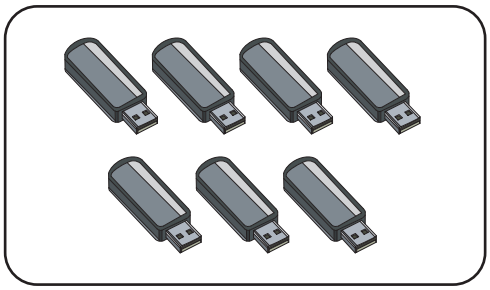 – 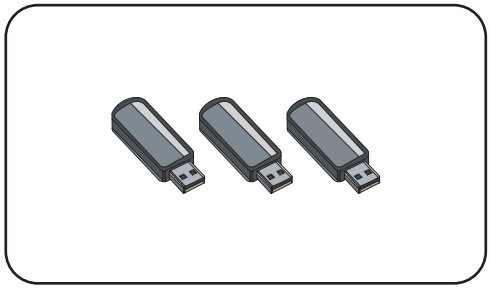 = _____

3) 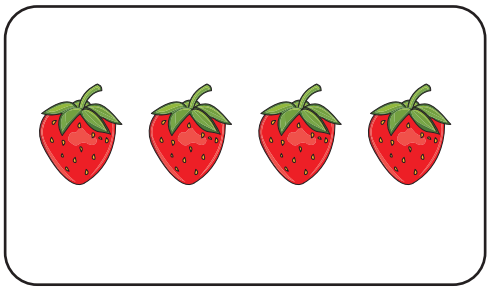 – 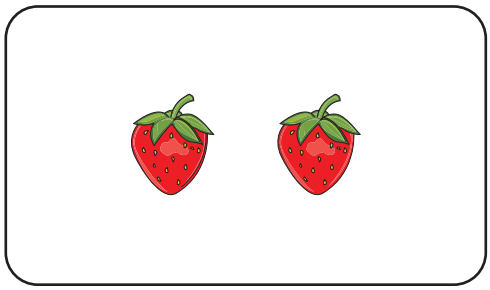 = _____

4) 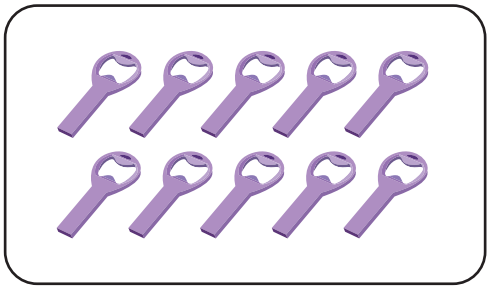 – 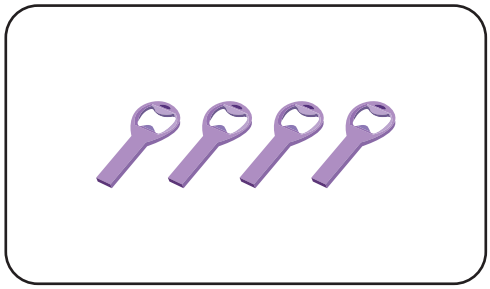 = _____

5) 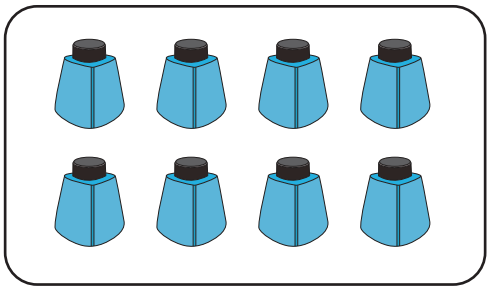 – 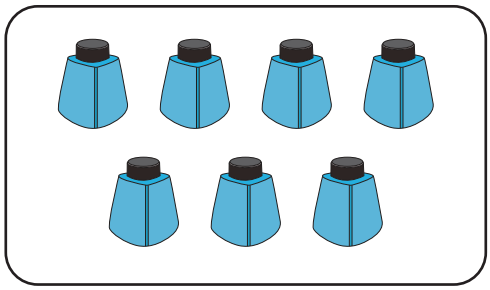 = _____