Number Line Subtraction | 0 - 10

Read each number line and find the difference.

1)

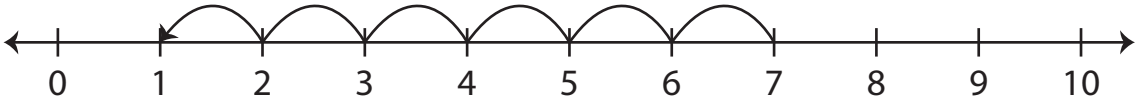

7 – 6 = _____

2)

3)

4)

Preview

Become a member to unlock unrestricted access to both printable and online worksheets.

www.tutoringhour.com

5)

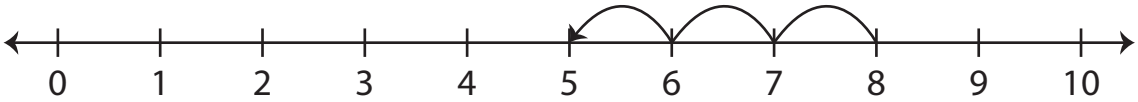

8 – 3 = _____

6)

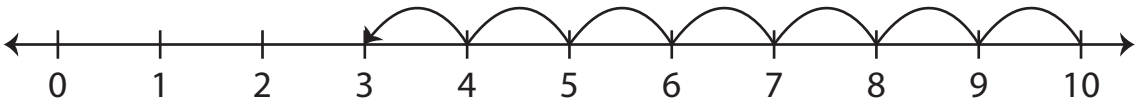

10 – 7 = _____