Number Line Subtraction | 0 - 5

Read each number line and solve the problem.

1)

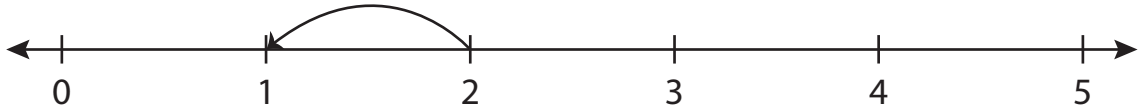

2 – 1 = ☐

2)

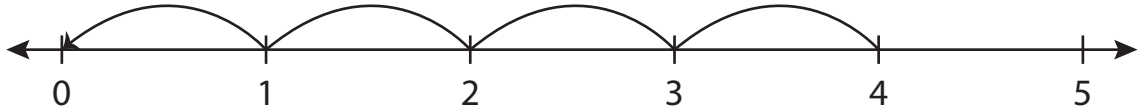

4 – 4 = ☐

3)

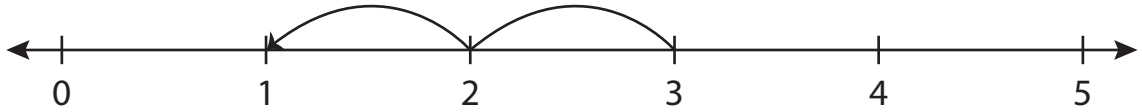

3 – 2 = ☐

4)

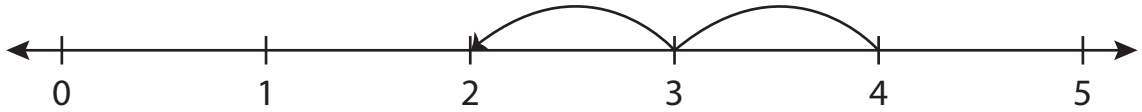

4 – 2 = ☐

5)

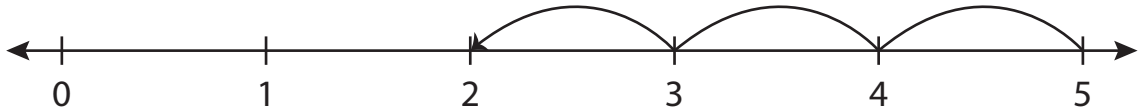

5 – 3 = ☐

6)

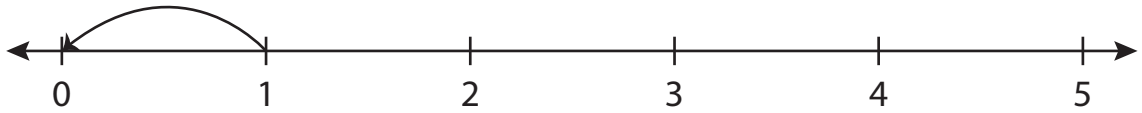

1 – 1 = ☐