Number Line Subtraction | 0 - 5

Indicate hops on each number line and complete the subtraction sentences.

1)

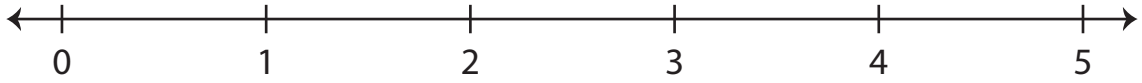

5 – 4 = _____

2) 4 – 2 =

Preview

Become a member to unlock unrestricted access to both printable and online worksheets.

www.tutoringhour.com

3)

4)

5)

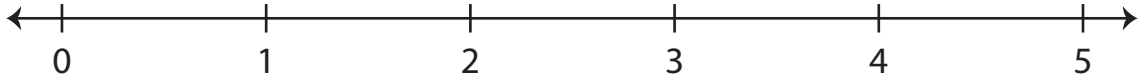

1 – 1 = _____

6)

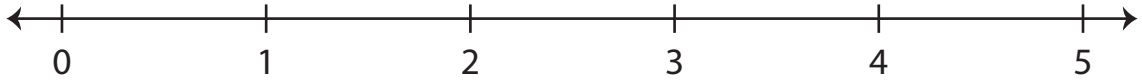

5 – 2 = _____