Slope of the Roof

Find the slope of each roof. (The slope should be positive)

1)

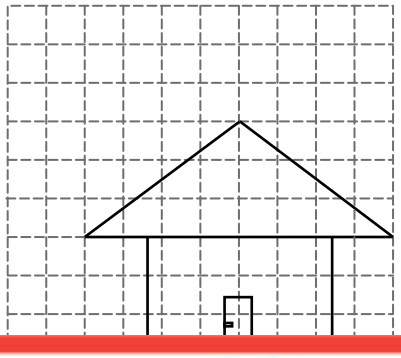

2)

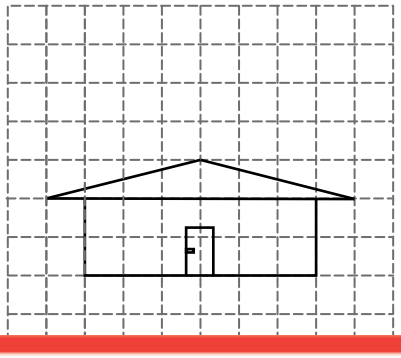

3)

Preview

Become a member to unlock unrestricted access to both printable and online worksheets.

www.tutoringhour.com

5)

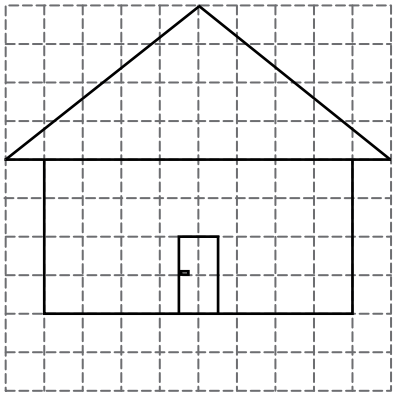

Slope of the roof =

6)

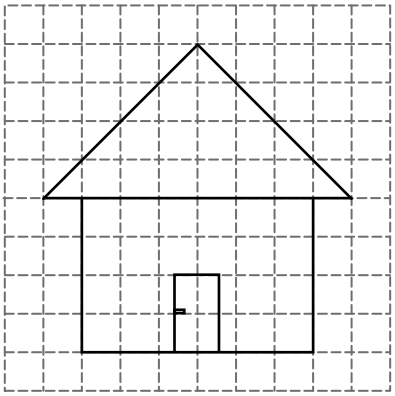

Slope of the roof =