Skip Counting by 10s

A) Skip count by 10s, and find the total number of items.

1) 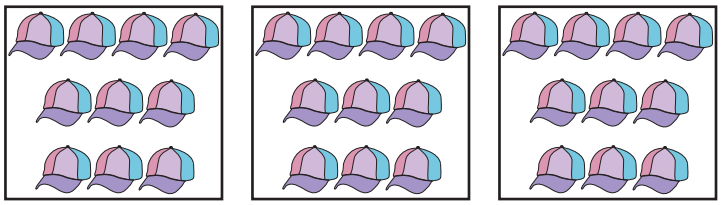 _____

2) 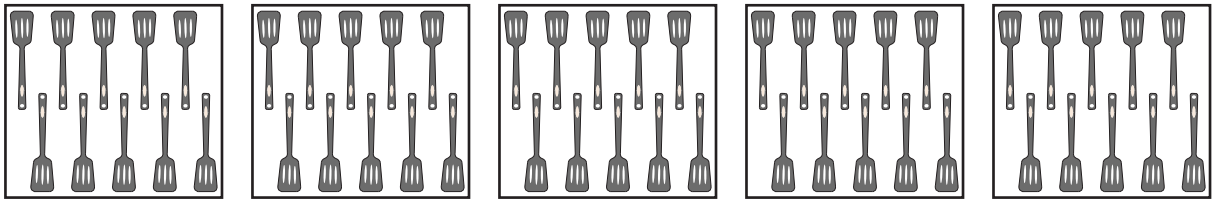 _____

3) 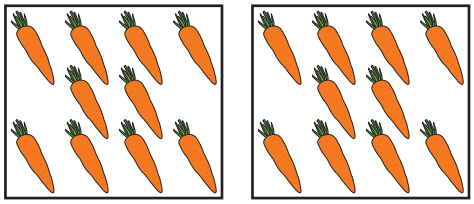 _____

B) Skip count by 10s, and write the missing numbers.

1)	40	50		70	
2)	20	30	40		
3)	60	70			100
4)	10	20		40	