Rectangles | Finding Length of the Diagonal

Find the length of the diagonal of each rectangle. Round your answer to the nearest tenth.

1)

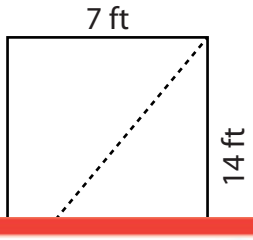

2)

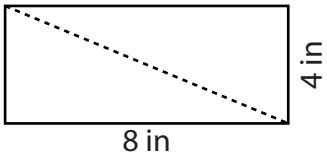

3)

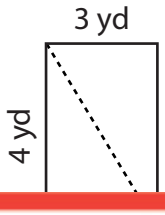

D

4)

D

Preview

Become a member to unlock unrestricted access to both printable and online worksheets.

www.tutoringhour.com

7)

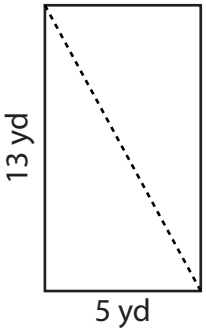

Diagonal = _____

8)

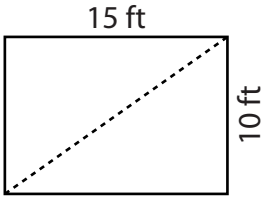

Diagonal = _____

9)

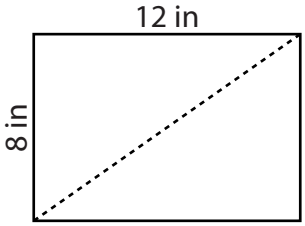

Diagonal = _____