Points, Lines, and Planes

Observe the figures and answer.

1)

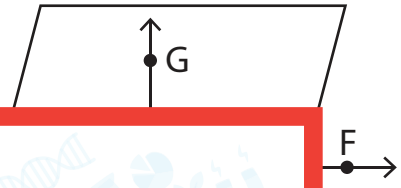

a) Which points are not collinear with the points G and H?

_____

b) Name a pair of opposite rays.

_____

c)

d)

e)

Preview

Become a member to unlock unrestricted access to both printable and online worksheets.

www.tutoringhour.com

2) ?

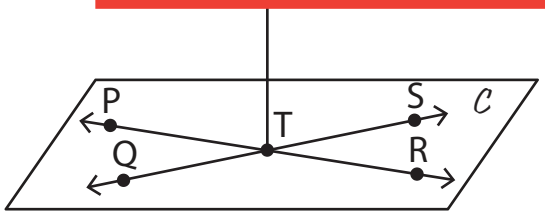

c) Write a set of points that are not coplanar.

_____

d) Write the coplanar lines.

_____

e) Name the plane in two ways.

_____