Perimeter of a Square

Answer Key

Find the perimeter of each square.

1)

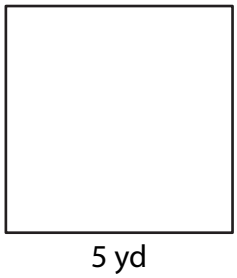

Perimeter = **20 yd**

2)

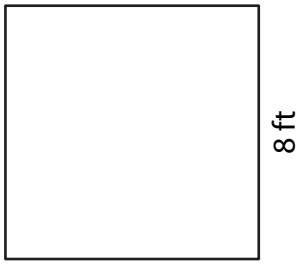

Perimeter = **32 ft**

3)

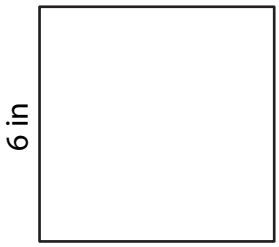

Perimeter = **24 in**

4)

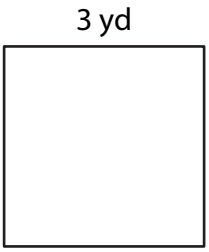

Perimeter = **12 yd**

5)

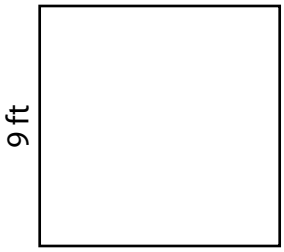

Mr. Thompson wants to build a fence around a small vegetable garden, which has a side length of 9 feet. What will be the total length of the fence he needs to build around the garden?

36 feet

6)

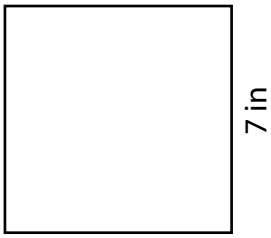

Sally is making a square picture frame with each side measuring 7 inches. What is the total length of wood she will need to make the frame?

28 inches