Perimeter of a Square

Answer Key

Find the perimeter of each square.

1)

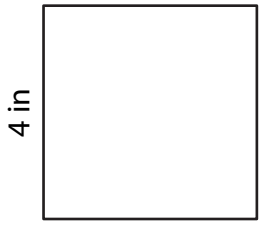

Perimeter = **16 in**

2)

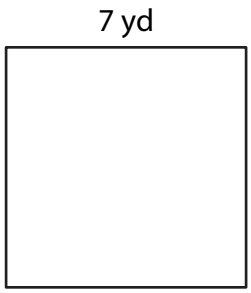

Perimeter = **28 yd**

3)

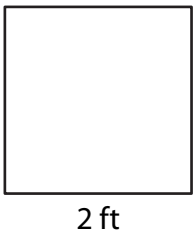

Perimeter = **8 ft**

4)

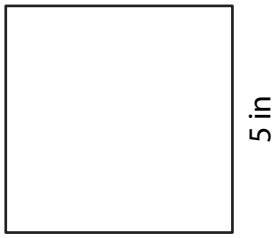

Perimeter = **20 in**

5)

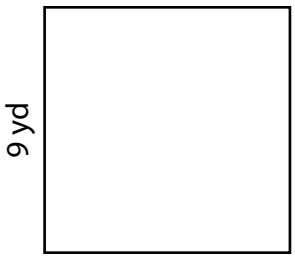

A square playground has a side length of 9 yards. The school is planning to put a boundary rope around it. How many yards of rope will they need?

36 yards

6)

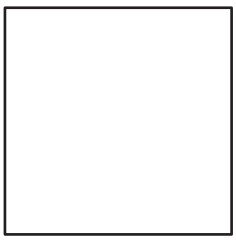

Eric wants to install a border of lights around the square window in the living room. If each side measures 6 feet, what is the total length of lights she will need?

24 feet