Perimeter of a Rectangle

Find the perimeter of each rectangle.

1)

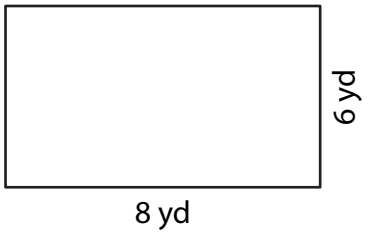

Perimeter = _____

2)

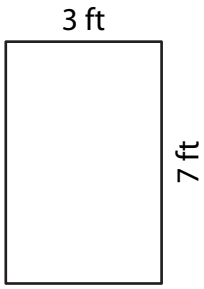

Perimeter = _____

3)

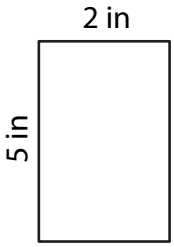

Perimeter = _____

4)

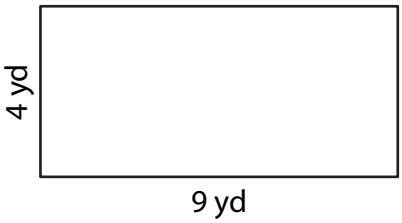

Perimeter = _____

5)

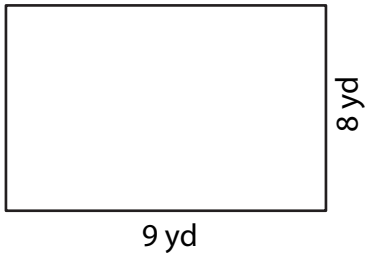

The school playground is rectangular and measures 9 yards in length and 8 yards in width. How many yards of fencing will be required to enclose the playground?

_____

6)

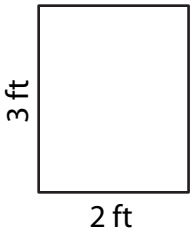

A rectangular bulletin board measures 3 feet in length and 2 feet in width. How many feet of border material will be needed to frame the bulletin board?

_____