Perimeter of a Quadrilateral

Answer Key

Find the perimeter of each quadrilateral.

1)

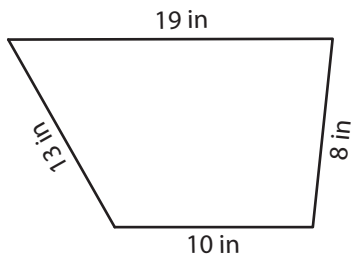

Perimeter = **50 in**

2)

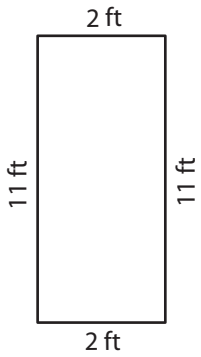

Perimeter = **26 ft**

3)

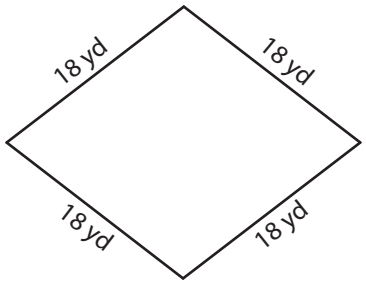

Perimeter = **72 yd**

4)

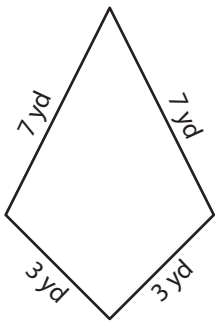

Perimeter = **20 yd**

5)

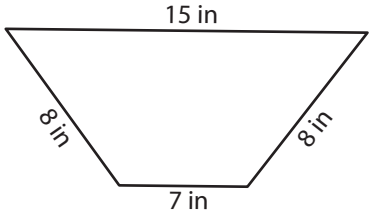

Perimeter = **38 in**

6)

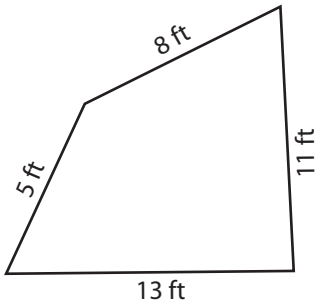

Perimeter = **37 ft**

7)

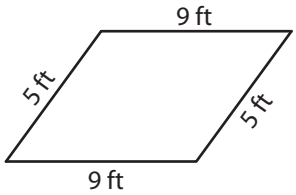

Perimeter = **28 ft**

8)

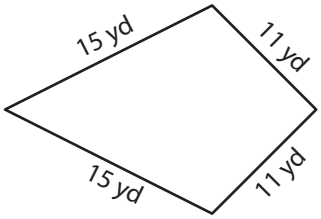

Perimeter = **52 yd**

9)

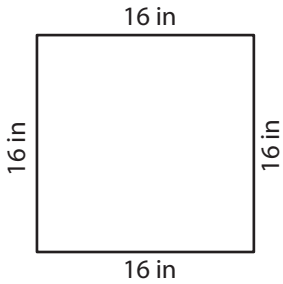

Perimeter = **64 in**