Percentage of Shaded Regions | Shapes

Answer Key

Calculate the percentage of the shaded region in each shape.

1)

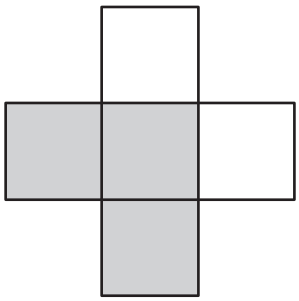

60%

2)

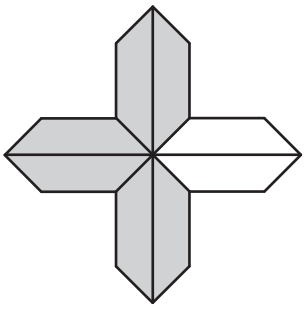

75%

3)

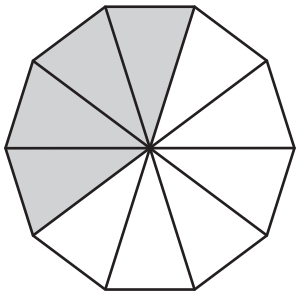

40%

4)

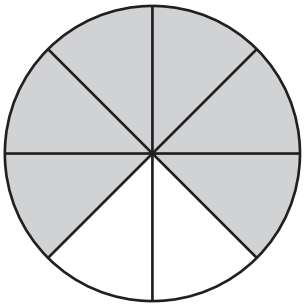

75%

5)

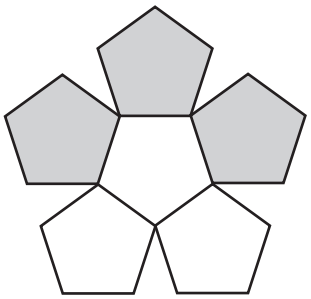

50%

6)

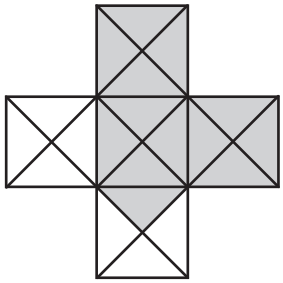

65%

7)

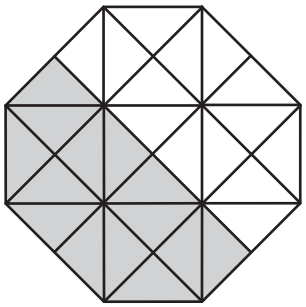

50%

8)

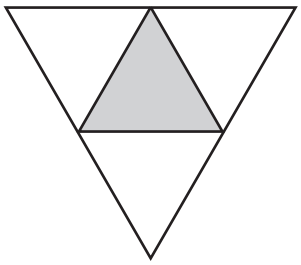

25%

9)

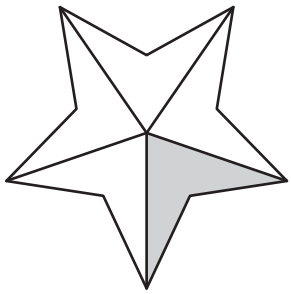

20%