Percentage of Shaded Regions | Shapes

Answer Key

Calculate the percentage of the shaded region in each shape.

1)

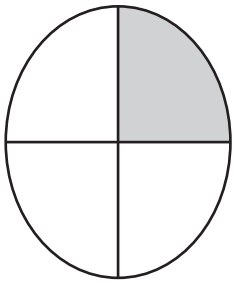

25%

2)

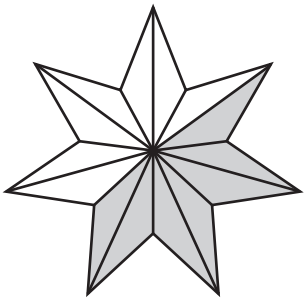

50%

3)

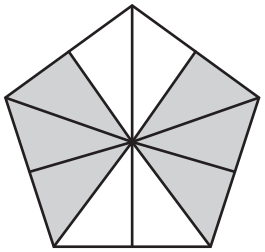

60%

4)

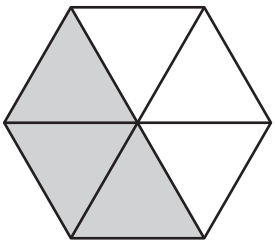

50%

5)

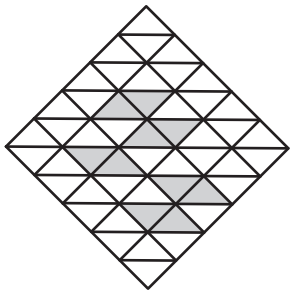

20%

6)

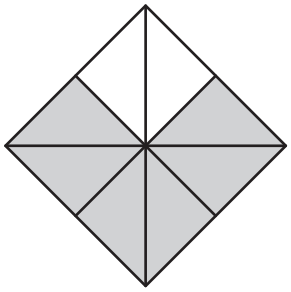

75%

7)

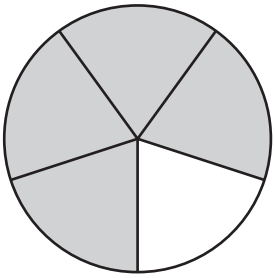

80%

8)

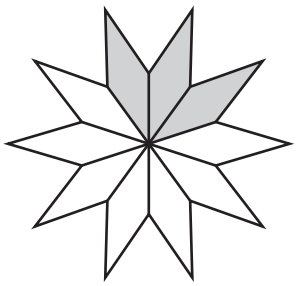

30%

9)

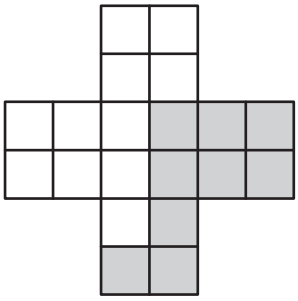

45%