Percentage of Shaded Regions | Shapes

Answer Key

Calculate the percentage of the shaded region in each shape.

1)

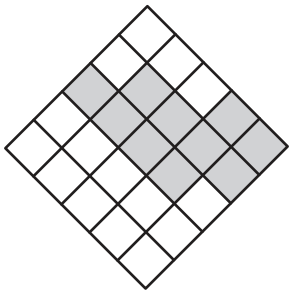

40%

2)

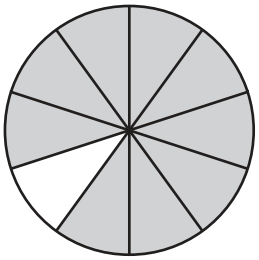

90%

3)

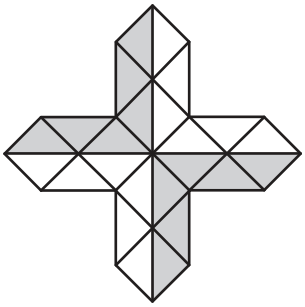

50%

4)

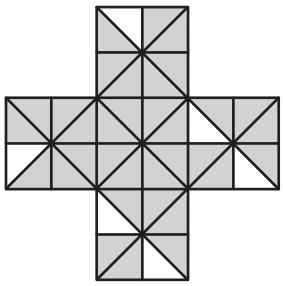

85%

5)

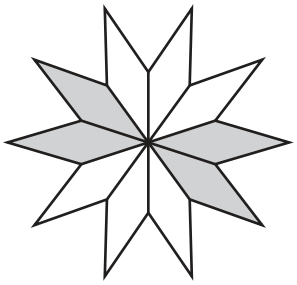

40%

6)

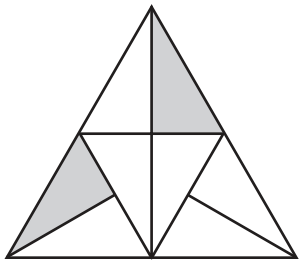

25%

7)

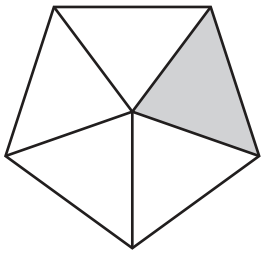

20%

8)

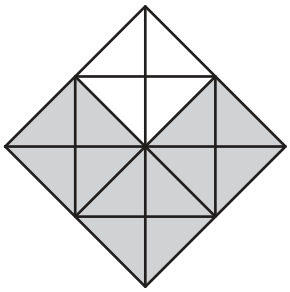

75%

9)

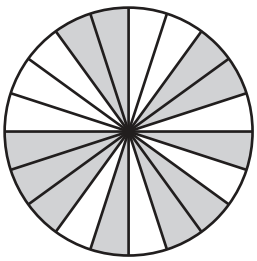

55%