Percentage of Shaded Regions | Grids

Calculate the percentage of the shaded region in each grid.

1)

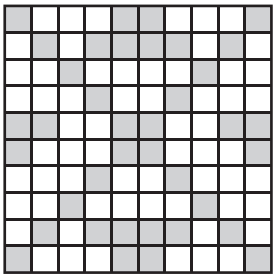

2)

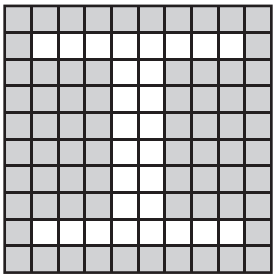

3)

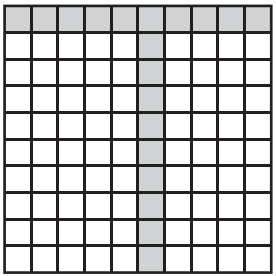

4)

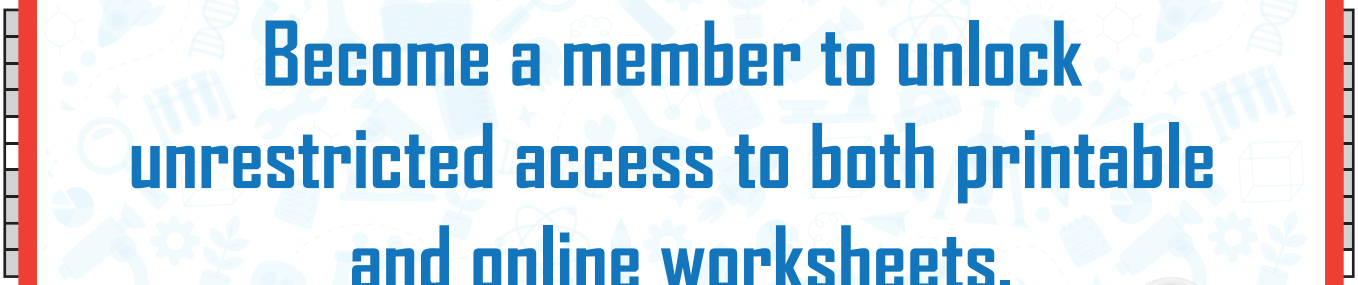

Preview

Become a member to unlock unrestricted access to both printable and online worksheets.

www.tutoringhour.com

7)

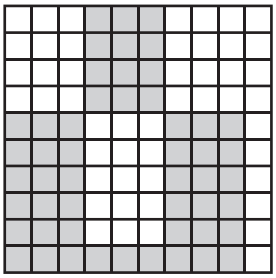

8)

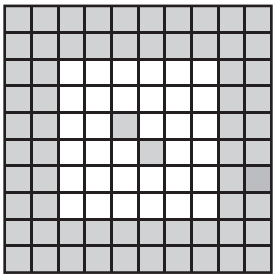

9)

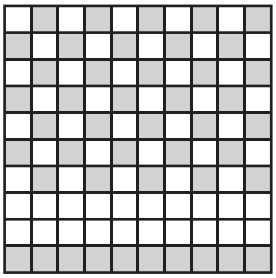