Ordered Pairs

A) Plot each point on the coordinate plane.

1) X(5, 8)

2) Q(4, 1)

3) B(3, 4)

4) K(2, 3)

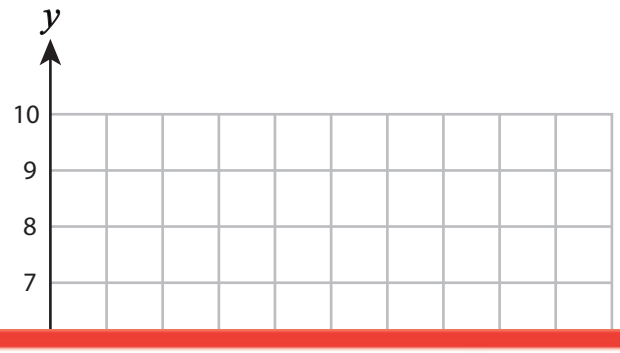

5) G

7) W

9) H

Preview

Become a member to unlock unrestricted access to both printable and online worksheets.

www.tutoringhour.com

B)

1

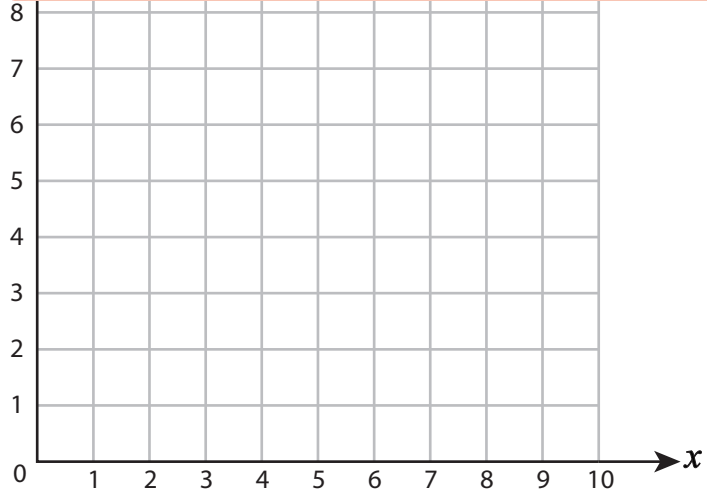

12) Draw a □ at (10, 5).

13) Draw a ▭ at (3, 6).

14) Draw a △ at (0, 3).

15) Draw a ☆ at (6, 7).