Subtracting Money

Subtract the price of the object from the money in each wallet and write the amount left after purchase.

1) 67¢ – 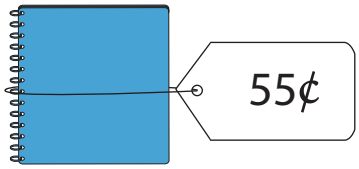

=

2) 10¢ – 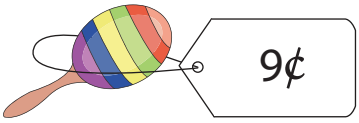

=

3) 23¢ – 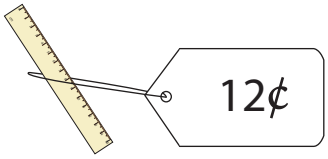

=

4) 75¢ – 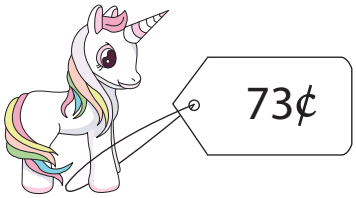

=

5) 38¢ – 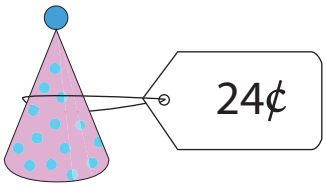

=

6) 59¢ – 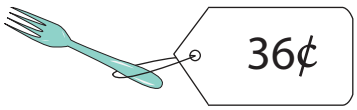

=