Subtracting Money

Subtract the price of the object from the money in each wallet and write the amount left after purchase.

1) 13¢ – 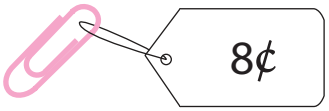

=

2)

3)

4)

Preview

Become a member to unlock unrestricted access to both printable and online worksheets.

www.tutoringhour.com

5) 70¢ – 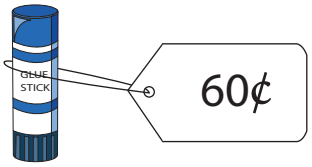

=

6) 44¢ – 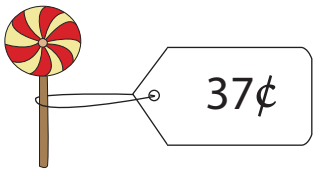

=