Subtracting Money

Store 1 and Store 2 offer same products at different prices. Compare the prices to determine how much Ruby has saved or lost.

Store 1	Store 2
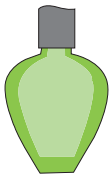 $5.19 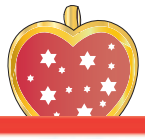 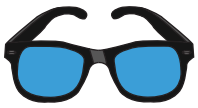 $10.01	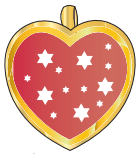 $8.54 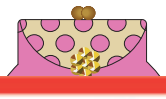 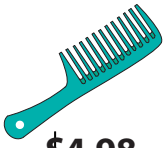 $4.98

Preview

Become a member to unlock unrestricted access to both printable and online worksheets.

www.tutoringhour.com

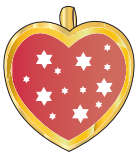	2		
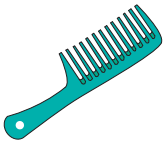	1		
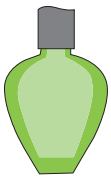	2		