Exchanging Coins

A) Write how many coins of the other denomination you will need to make the values equivalent.

1) **25** 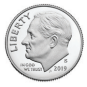 = ( ) 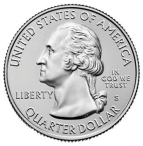

2) **50** 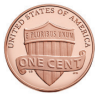 = ( ) 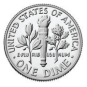

3) **8**

Preview

Become a member to unlock unrestricted access to both printable and online worksheets.

www.tutoringhour.com

B)

1)

☐ 1 nickel ☐ 1 dime

2) Which of the following has the same value as 1 dime?

☐ 10 pennies ☐ 2 quarters