Combination of Coins

Show two different ways to make the given amounts.

1) **37¢**

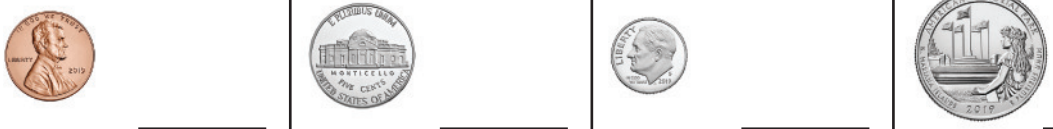
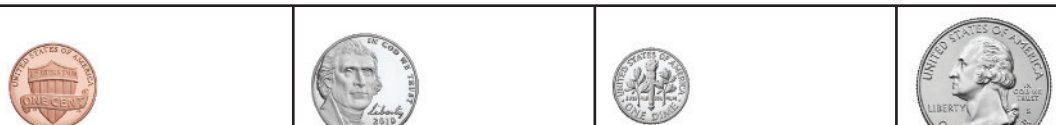

2) **54¢**

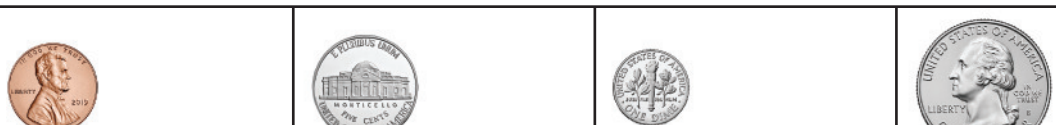
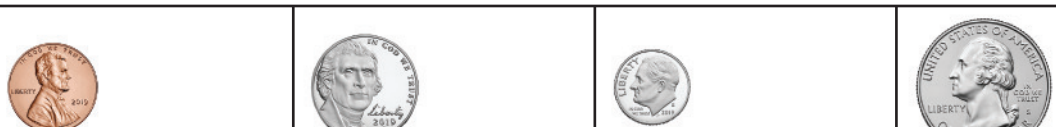

3) **85¢**

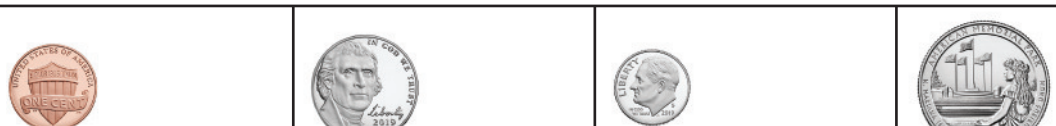
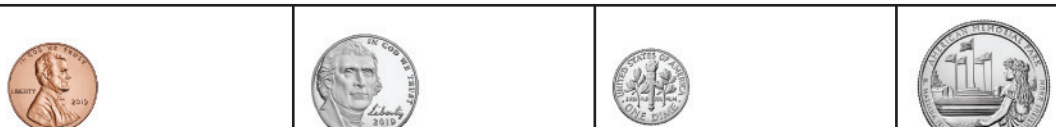

4) **28¢**

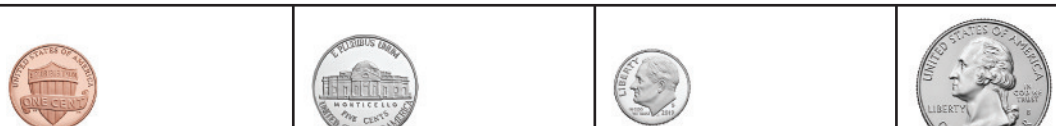
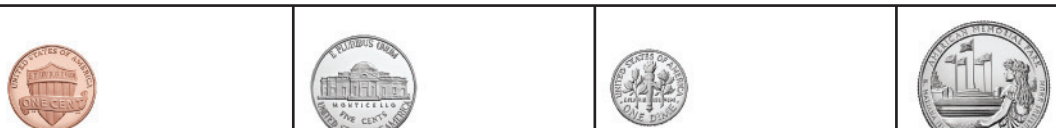