Counting Nickels

Count the nickels in each set and write the total value in cents.

1)	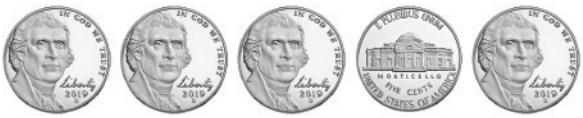	_____ ¢
2)	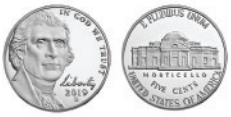	_____ ¢
3)	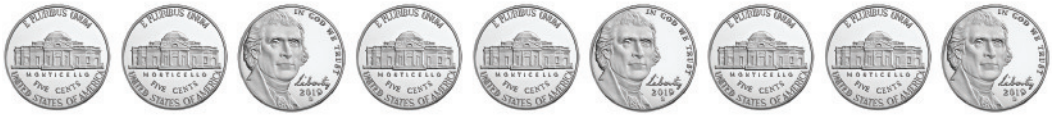	_____ ¢
4)	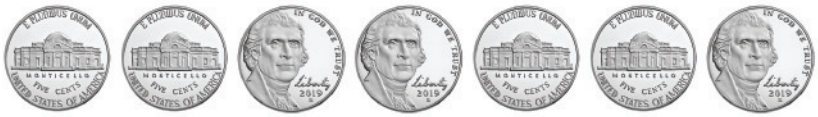	_____ ¢
5)	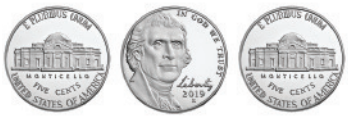	_____ ¢
6)	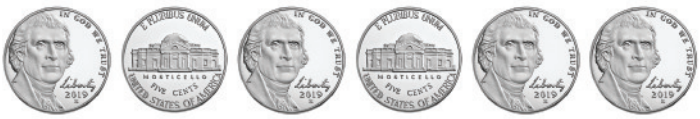	_____ ¢
7)	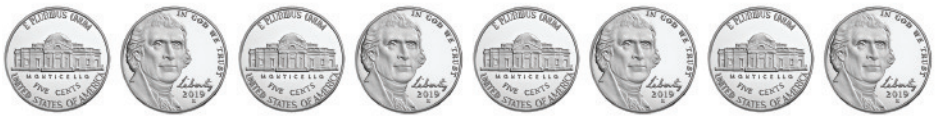	_____ ¢