Fewest Coins

Write the minimum number of coins that make each given value.

1) 55¢ ➡ ☐ 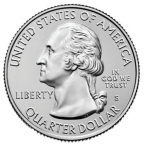 + ☐ 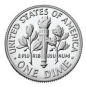 + ☐ 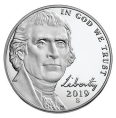 + ☐ 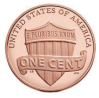

2) 46¢ ➡ ☐ 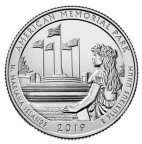 + ☐ 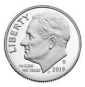 + ☐ 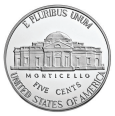 + ☐ 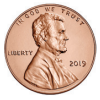

3) 92¢ ➡ ☐ 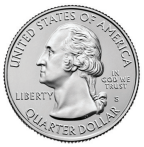 + ☐ 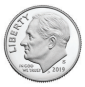 + ☐ 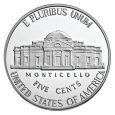 + ☐ 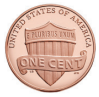

4) 19¢ ➡ ☐ 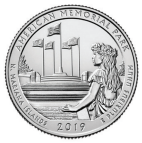 + ☐ 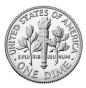 + ☐ 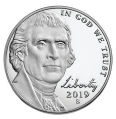 + ☐ 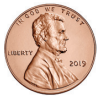

5) 73¢ ➡ ☐ 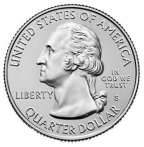 + ☐ 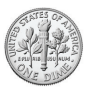 + ☐ 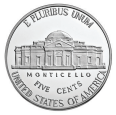 + ☐ 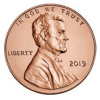