Fewest Coins

Write the minimum number of coins that make each given value.

1) 48¢ → ☐ 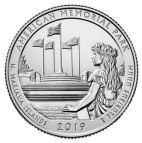 + ☐ 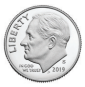 + ☐ 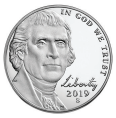 + ☐ 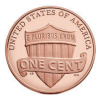

2) 87¢ → ☐ 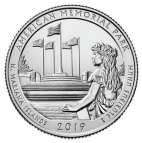 + ☐ 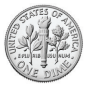 + ☐ 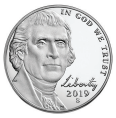 + ☐ 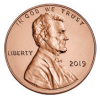

3) 21¢ → ☐ 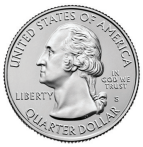 + ☐ 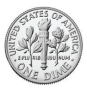 + ☐ 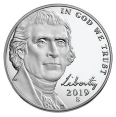 + ☐ 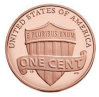

4) 30¢ → ☐ 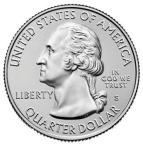 + ☐ 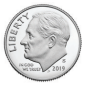 + ☐ 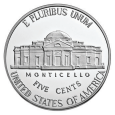 + ☐ 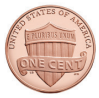

5) 65¢ → ☐ 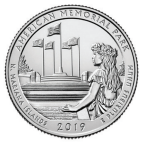 + ☐ 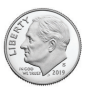 + ☐ 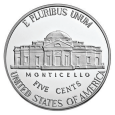 + ☐ 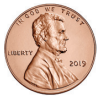