Fewest Coins

Answer Key

Write the minimum number of coins that make each given value.

1)

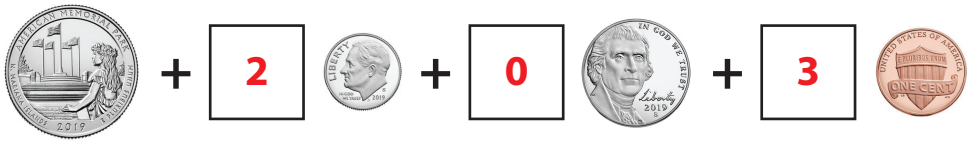

48¢ → 1 + 2 + 0 + 3

2)

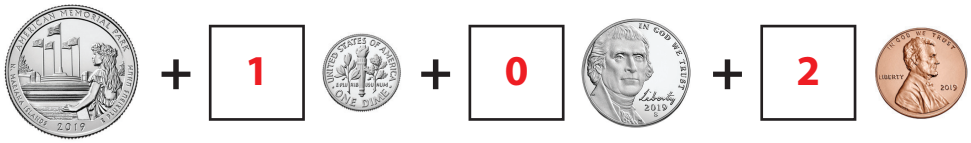

87¢ → 3 + 1 + 0 + 2

3)

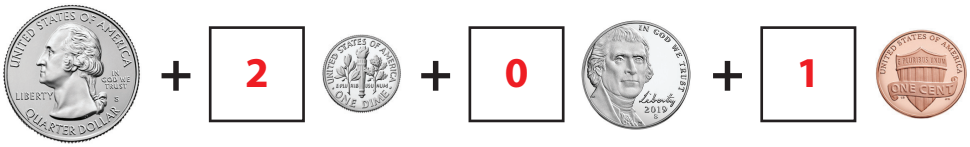

21¢ → 0 + 2 + 0 + 1

4)

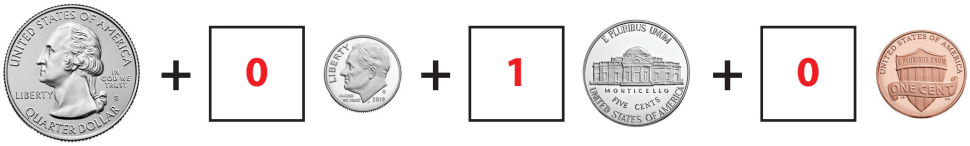

30¢ → 1 + 0 + 1 + 0

5)

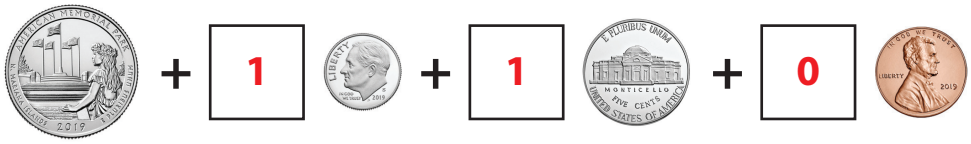

65¢ → 2 + 1 + 1 + 0