Counting Dimes

Count the dimes in each set and write the total value in cents.

1) 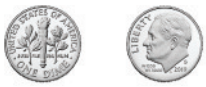 _____¢

2) 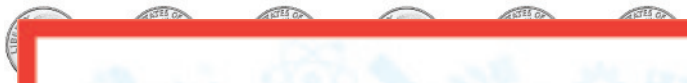 ____¢

3) ____¢

4) ____¢

5) ____¢

6) 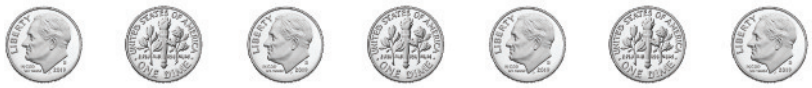 _____¢

7) 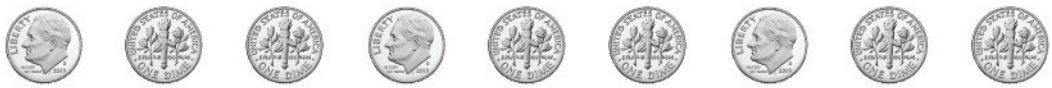 _____¢

Preview

Become a member to unlock unrestricted access to both printable and online worksheets.

www.tutoringhour.com