# Counting Coins

Count the coins in each set and write the total value in cents.

| | | |
|---|---|---|
| 1) | 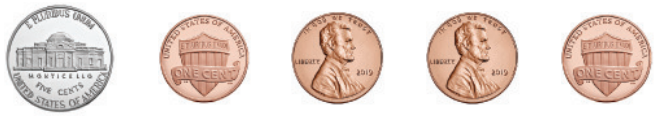 | _____ ¢ |
| 2) | 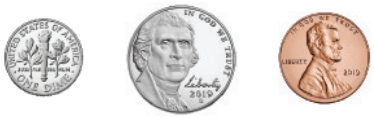 | _____ ¢ |
| 3) | 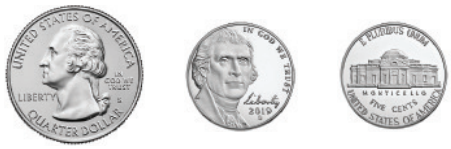 | _____ ¢ |
| 4) | 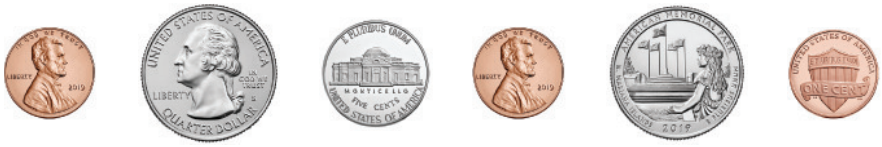 | _____ ¢ |
| 5) | 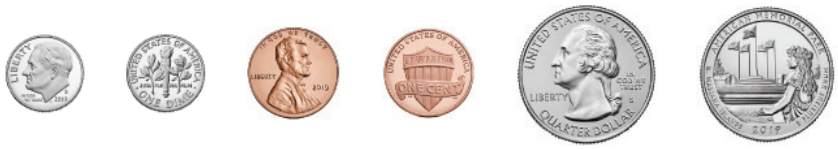 | _____ ¢ |
| 6) | 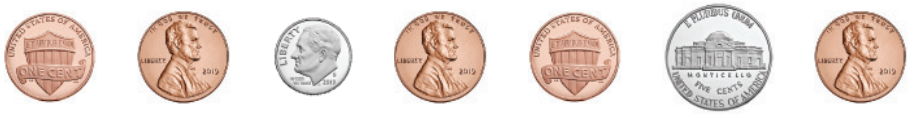 | _____ ¢ |
| 7) | 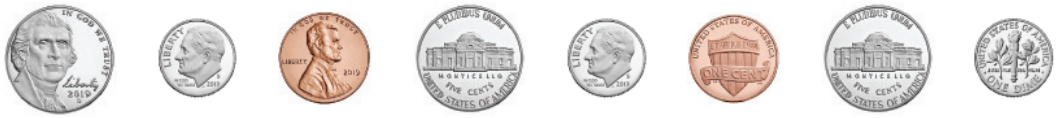 | _____ ¢ |