Comparing Money

Answer Key

Count the coins. Use >, <, or = to compare the money.

1) 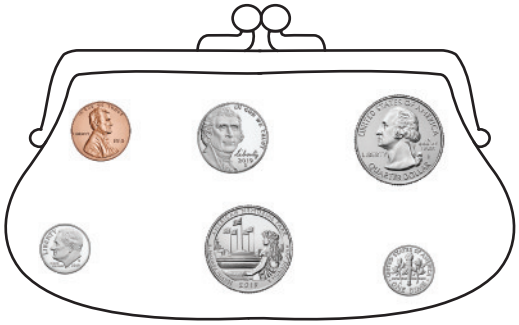 < 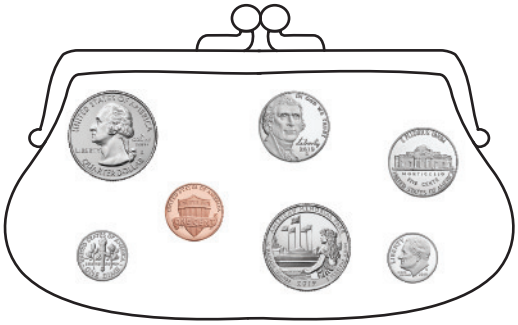

2) 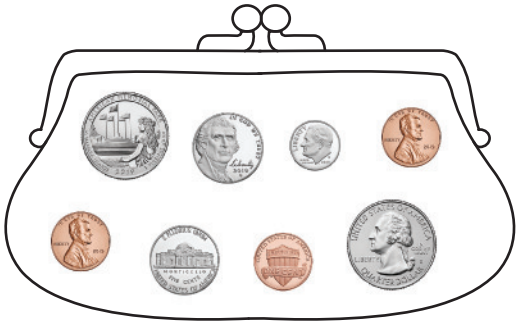 > 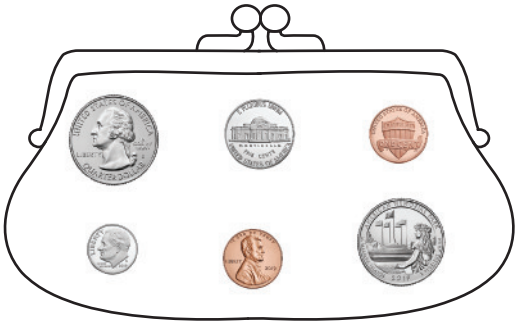

3) 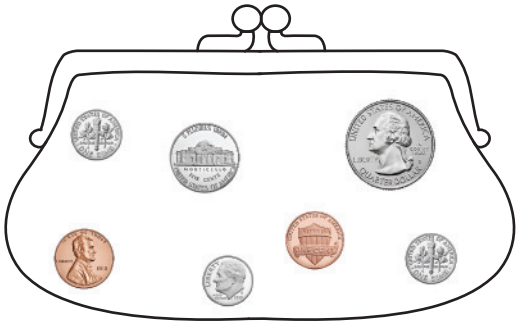 < 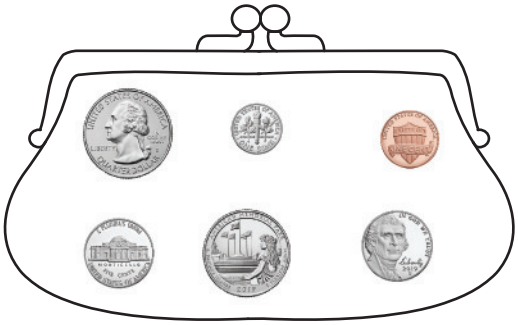

4) 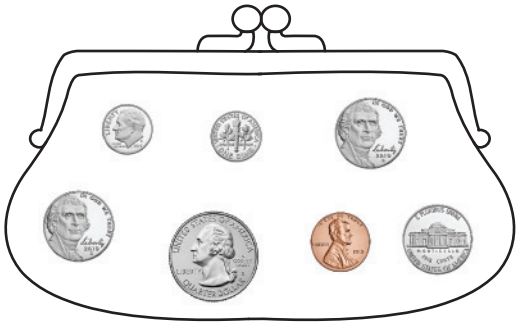 > 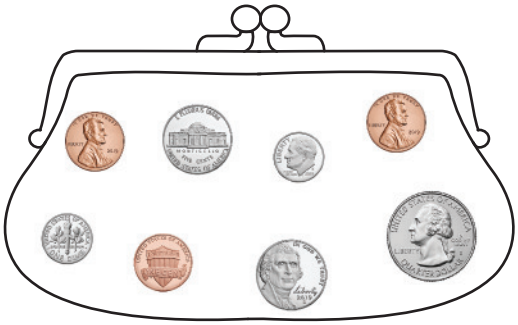

5) 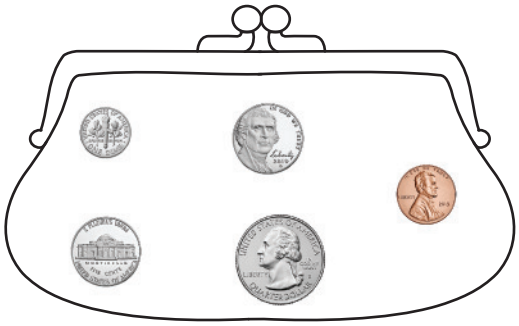 = 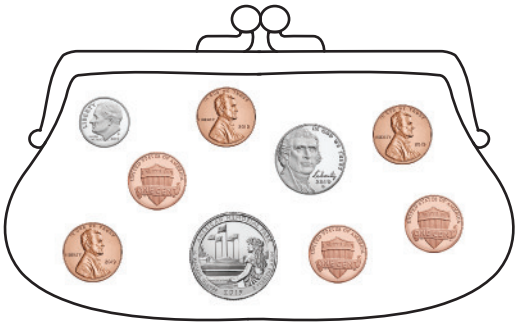